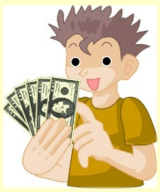

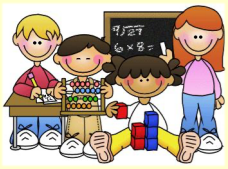

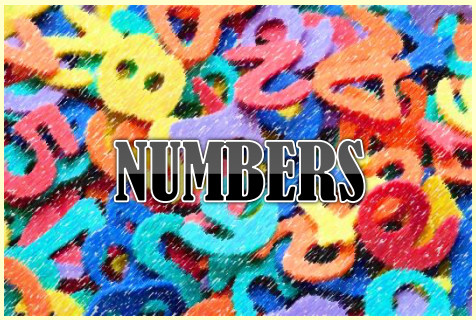

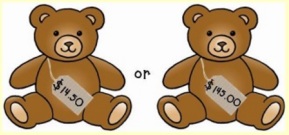

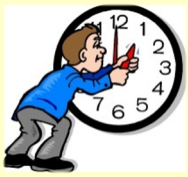

Numbers are expressed by a word, symbol, or figure, representing a particular quantity and used in counting and making calculations. In English we have the natural numbers from 0 to 10 and then different rules are applied to form the next numbers.

1. Point with an arrow the name of the number:

1	three	6	nine
2	one	7	eight
3	five	8	ten
4	two	9	seven
5	four	10	six

11	eleven
12	twelve

2. **FUN FACT!** *Following the rule of "teen" it should be oneteen and twoteen, but as many other people, European ancestors counted only to a dozen and in Old English eleven actually means "one left after ten" and twelve "two left after ten". Then Napoleon adopted the decimal system and all the other numbers*

3. Complete with the right letters the following written numbers:

The rule of "TEEN"

13	thirteen
14	four_ _ _ _
15	fif_ _ _ _
16	six_ _ _ _
17	seven_ _ _ _
18	eigh_ _ _ _
19	nine_ _ _ _

4. Write down the following numbers:

The rule of "TY"

20	twenty
_ _	thirty
_ _	forty
_ _	fifty
_ _	sixty
_ _	seventy
_ _	eighty
_ _	ninety

5. If the rule is to add the decimal number and then the unit number, how would you write:

21	twenty - one
32	thirty -_ _ _
43	_ _ _ _ _- three
54	fifty - _ _ _ _
65	_ _ _ _ _- _ _ _ _
_ _	seventy - six
8_	_ _ _ _ _ _- seven
_ 8	ninety - _ _ _ _ _

22	_ _ _ _ _ _- _ _ _
33	_ _ _ _ _ _- _ _ _ _ _
44	_ _ _ _ _- _ _ _ _
55	_ _ _ _ _- _ _ _ _
66	_ _ _ _ _- _ _ _
77	_ _ _ _ _ _ _- _ _ _ _ _
88	_ _ _ _ _ _- _ _ _ _ _
99	_ _ _ _ _ _- _ _ _ _

6. And the big numbers are:

1 _ _ – one hundred 1. _ _ _ – one thousand 1. _ _ _ . _ _ _ – one million

7.

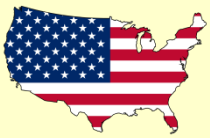

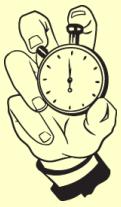

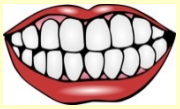

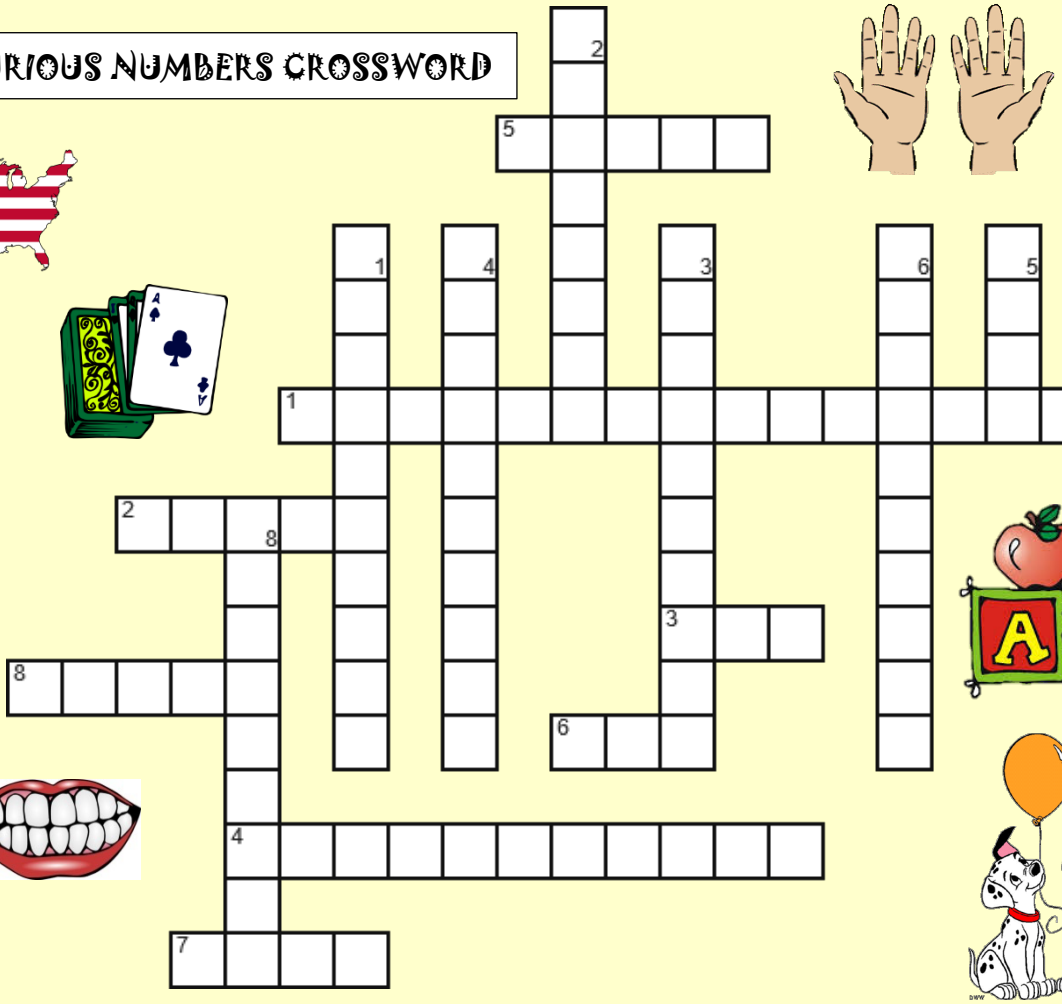

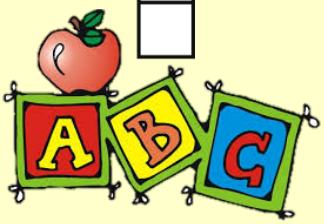

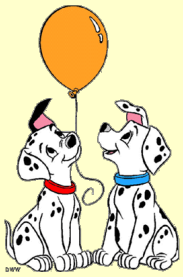

CURIOUS NUMBERS CROSSWORD

Across

1. dalmatians in the cartoon movie
2. states in United States of America
3. fingers in human hands
4. hours in a day
5. seconds in a minute
6. in German is zwei
7. in French is quatre
8. in Spanish is ocho

Down

1. number of letters in the alphabet
2. an unlucky number
3. number of teeth in a human mouth
4. the boiling point of water
5. the freezing point of water
6. the legal age to drink in USA
7. my sweet... representing the age when a teenage girl becomes a woman in USA
8. cards in a deck

8. Calculate in writing:

thirteen + ten = _____

twenty-one + seven = _____

ninety-two + three = _____

fifty-three + twelve = _____

eight + thirteen = _____

seven + four = _____

twelve + twenty-nine = _____

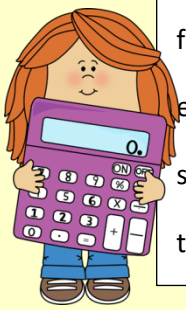

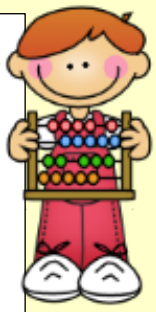

_ _ + _ _ = seventy-two

_ _ + _ _ = twenty-six

_ _ + _ _ = eighty-nine

_ _ + _ _ = one hundred

_ _ + _ _ = fifty

_ _ + _ _ = forty-eight

_ _ + _ _ = thirty-four

9. Color the unicorn following the exact directions

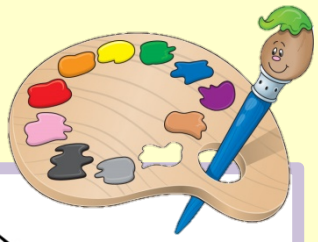

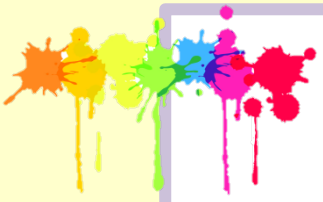

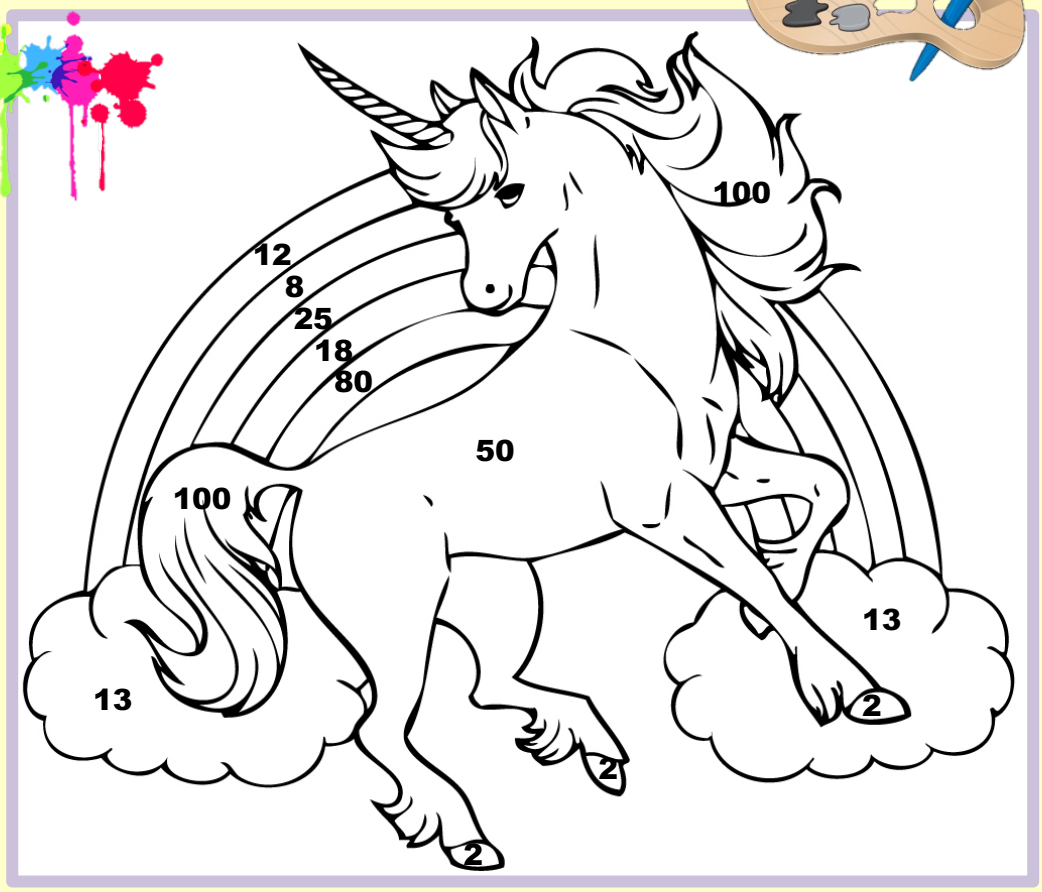

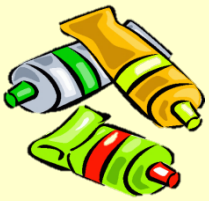

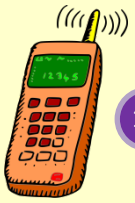

twelve – red
fifty – light pink
eight – orange
thirteen – light blue
twenty-five - yellow
eighteen – green
eighty – blue
two – brown
one hundred - purple

10. *Look in my agenda and write and tell the numbers of Carmen , Mark and Melissa.*

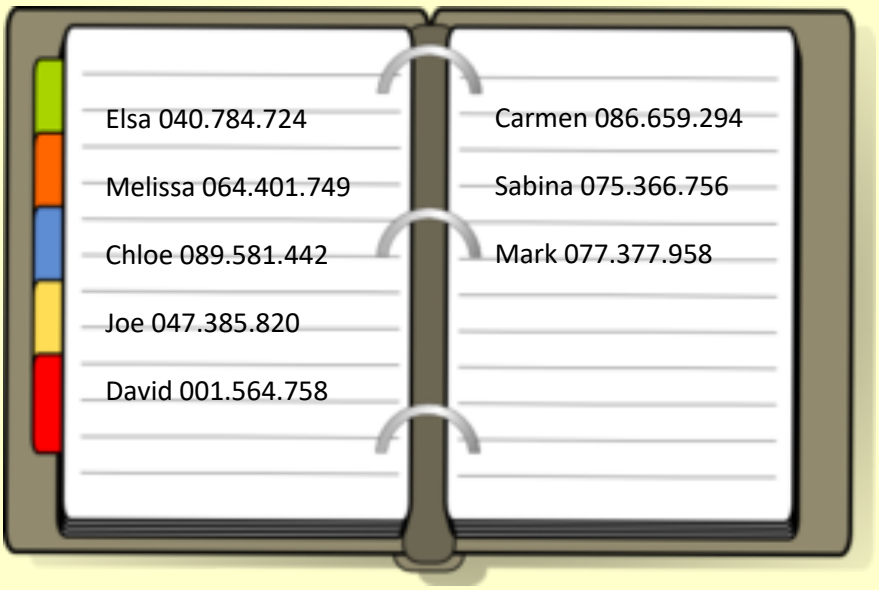

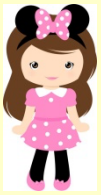

Carmen

.....

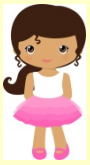

Melissa

.....

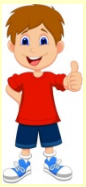

Mark

.....

11. ANSWER THESE QUESTIONS:

1. How old are you? .....
2. In what year where you born? .....
3. How many books have you read by now? .....
4. What is your phone number? .....
5. How many countries did you visit? .....

12.

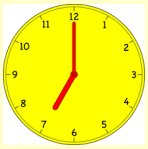

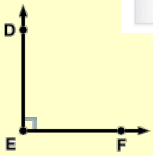

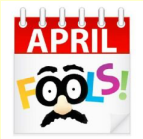

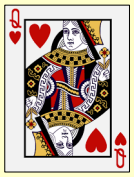

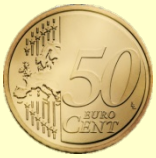

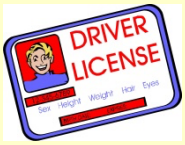

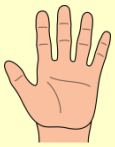

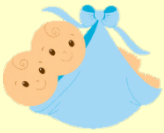

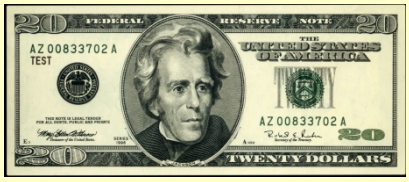

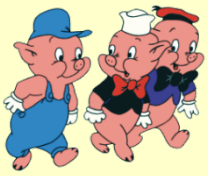

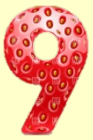

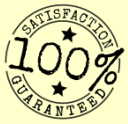

Trace a line following the ascending order of the numbers:

13. Desserts. How much does it cost?

Delicious Desserts Menu

Cookies ..... 2,50 $

Ice-cream ..... 7,25 $

Cherry pie .....8 $

Cupcake ..... 3,45 $

Donut ..... 2,75 $

Chocolate cake ... 12,20 $

Raspberry jelly ..... 5 $

Crème Brulee ..... 15 $

Waiter: Hi! What would you like today?

Sam: Hello! I would like a slice of . How much does it cost?

Waiter: It costs ..... But may I recommend you our at only ..... or our fresh for .....?

Sam: It sounds delicious. I will take 2 slices of and I must order also this appetizing to go. How much is in total?

Waiter: It costs .....

Sam: And for now I would like 6 and 2 .

Waiter: There you go! Enjoy! The total for your order is ....

Sam: Thank you! Everything looks so delicious!

14. What time is it?

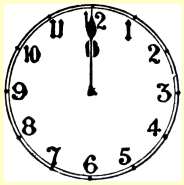
It's ..... o'clock

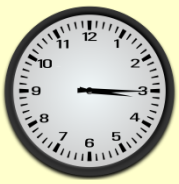
It's ....

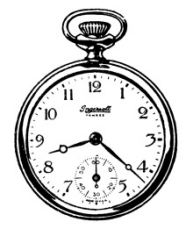
It's ....

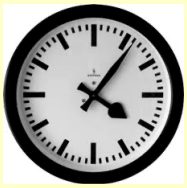
It's ....

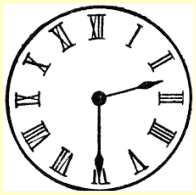
It's ....

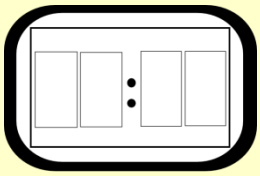
It's seven o'clock.

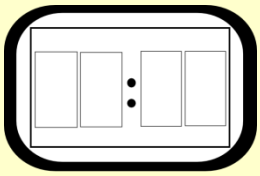
It's ten to ten.

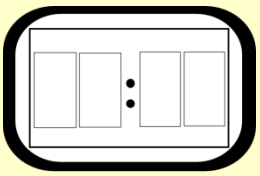
It's six thirty.

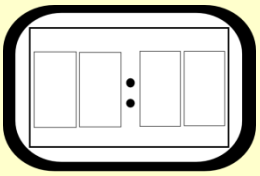
It's quarter to two.

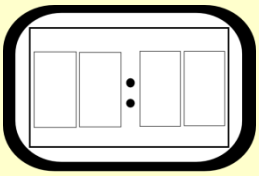
It's half past eight.

KEY

exercise 7

Across 1. 101, 2. 50, 3. 10, 4. 24, 5. 60, 6. 2, 7. 4, 8. 8

Down 1. 26, 2. 13, 3. 32, 4. 100, 5. 0, 6. 21, 7. 16, 8. 52

exercise 12

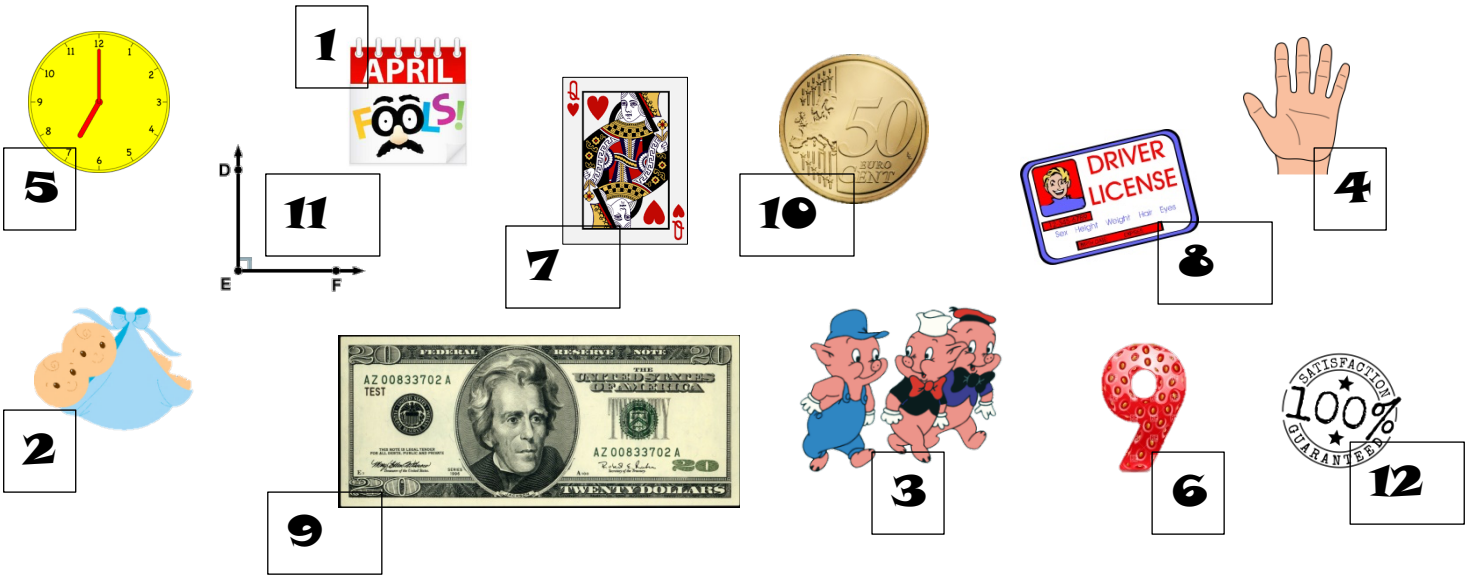

1 – 1 April is called April Fools
2 – twins
3 – three little pigs
4 – 5 fingers in a human hand
5 – it's 7 o'clock
6 – number 9
7 – queen of hearts or 12
8 – In USA you can get a driver's license when you turn 16
9 – 20 $
10 -50 cents
11 – right angle means 90°
12 – 100%