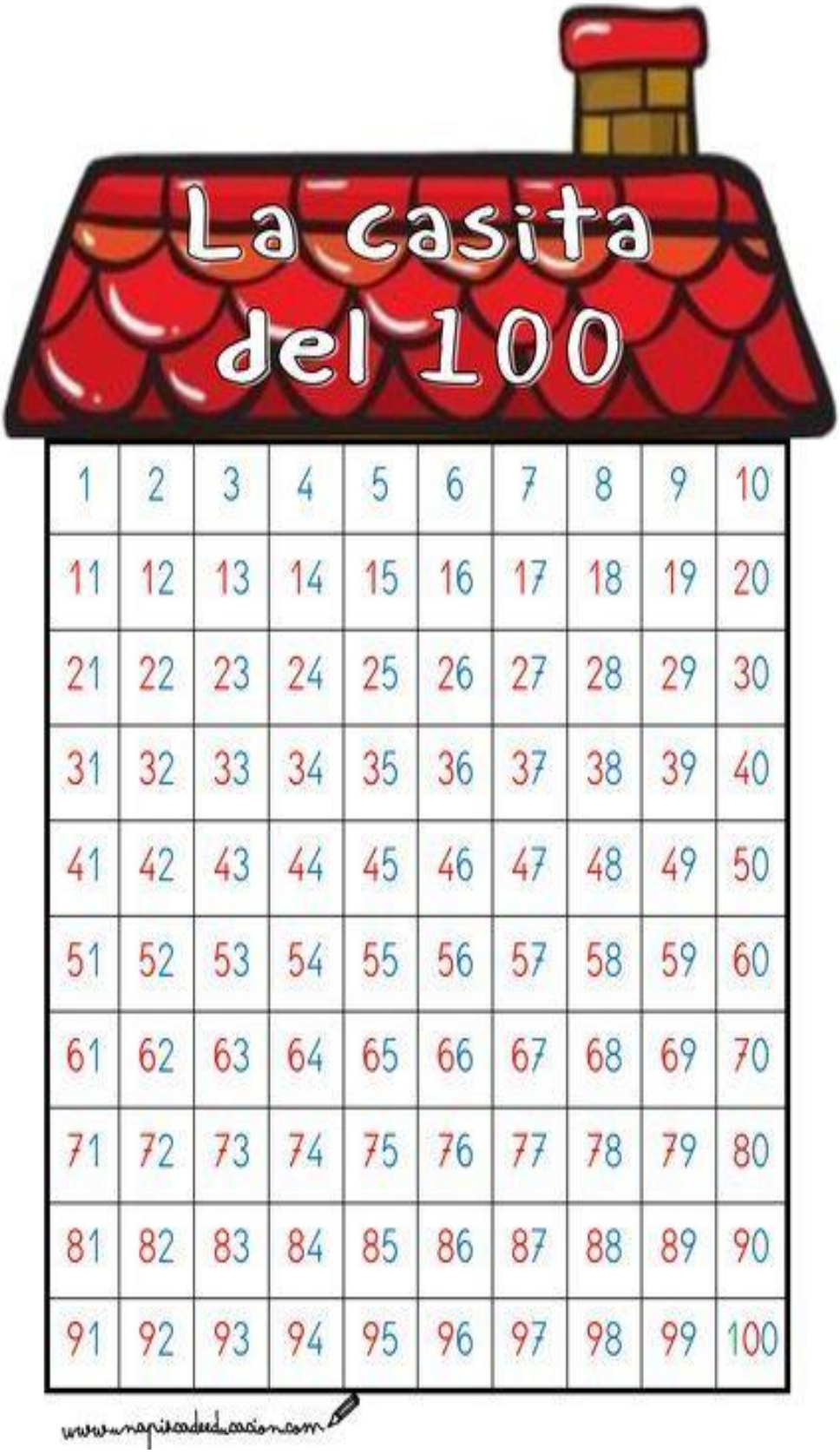

MATERIAL DE AXUDA PARA LEVAR A CABO O TRABALLO

BUSCA OS NÚMEROS E COLOREA

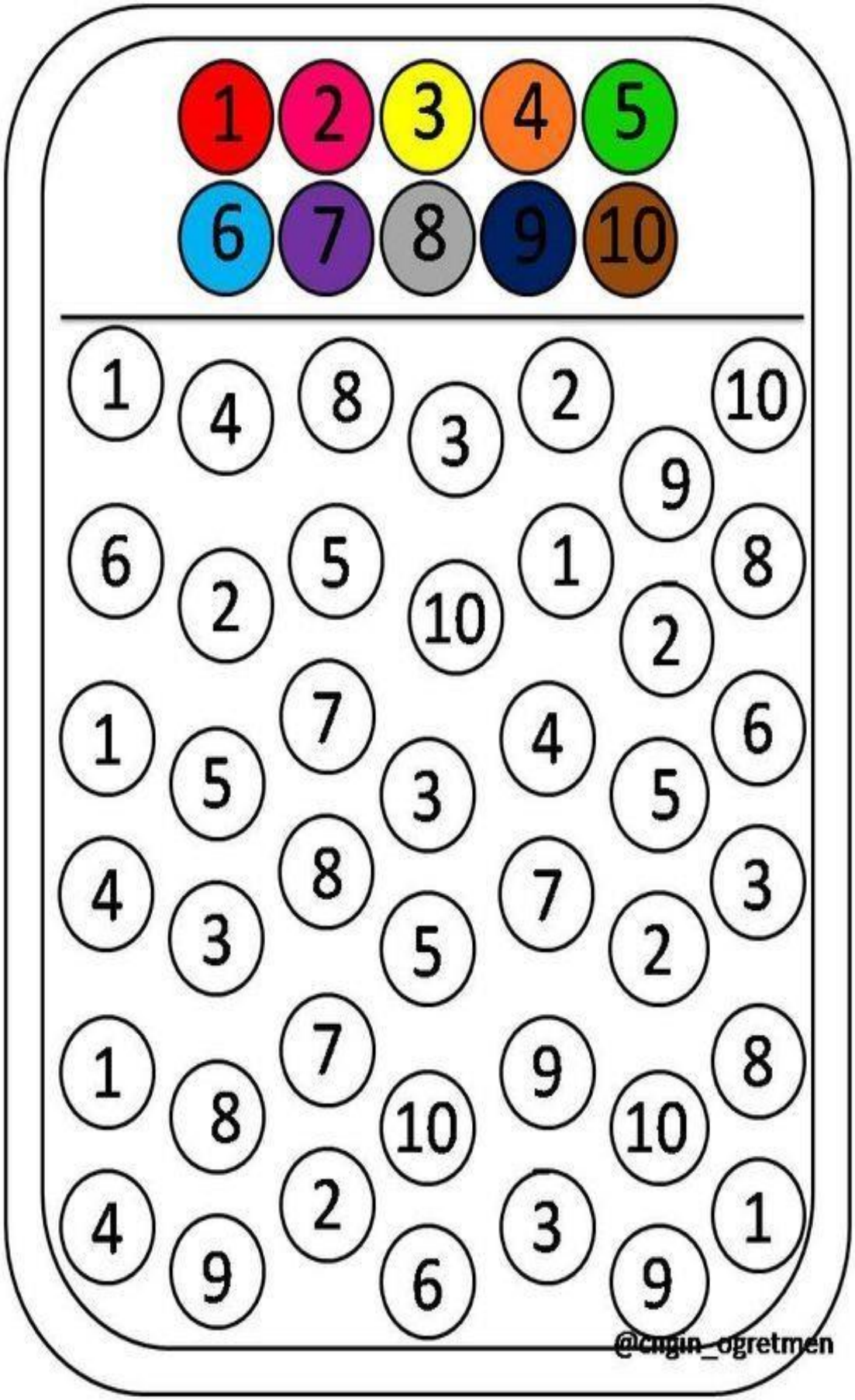

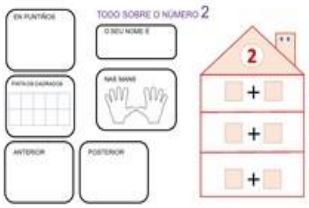

INDICACIÓNS IMPORTANTES PARA ESTE TRABALLO.

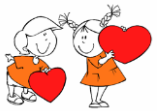

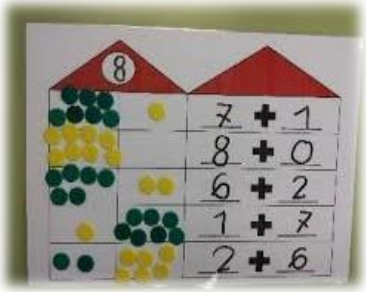

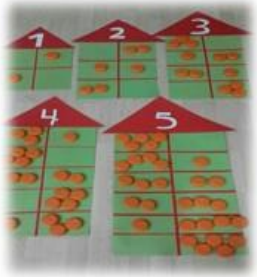

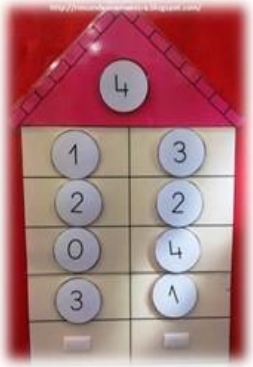

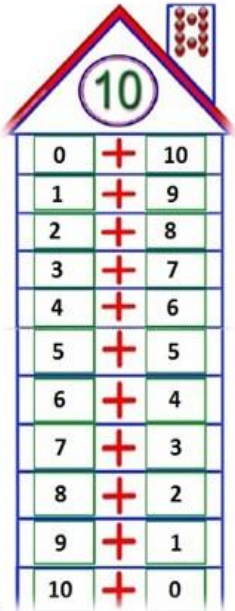

As casiñas que vemos para encher tratan a descomposición do número, por exemplo, se estou no número 6 o podo descompoñer en :

6+0
5+1
4+2
3+3
2+4
1+5
6+0

O ideal e ir facendoo con tapóns, palillos, garavanzos,…e despois ir completando nas casillas.
Son a base para as seguintes operación.

TODO SOBRE O NÚMERO 1

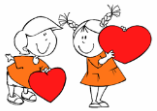

EN PUNTIÑOS

O SEU NOME É

PINTA OS CADRADOS

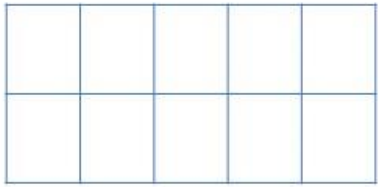

NAS MANS

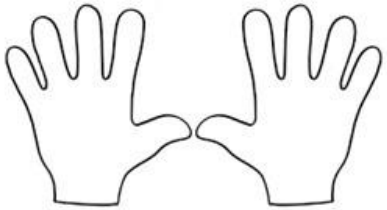

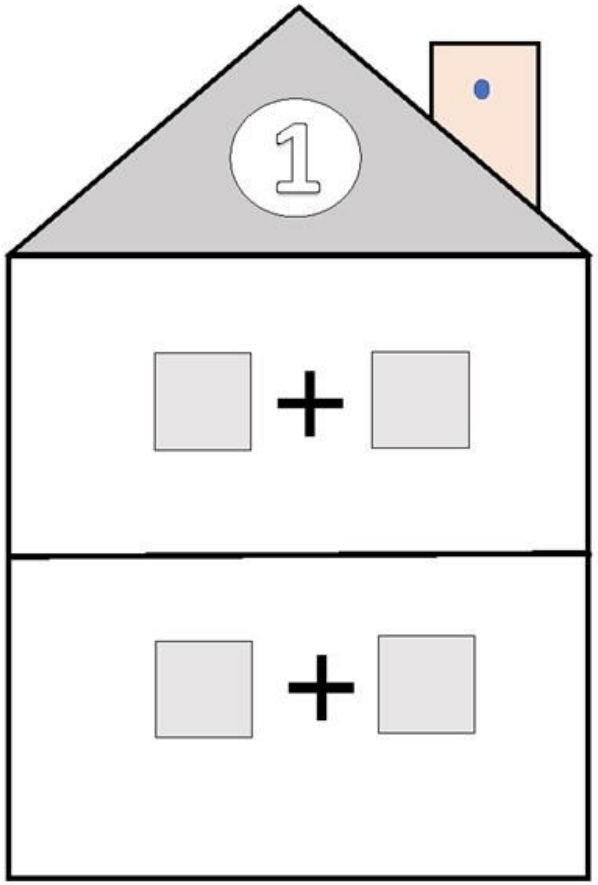

ANTERIOR

POSTERIOR

TODO SOBRE O NÚMERO 2

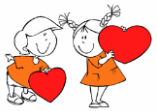

EN PUNTIÑOS

O SEU NOME É

PINTA OS CADRADOS

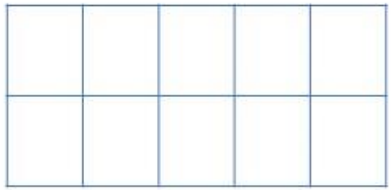

NAS MANS

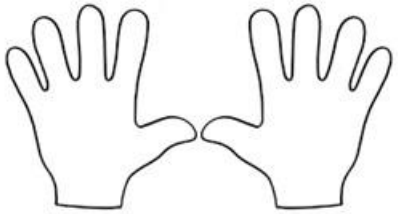

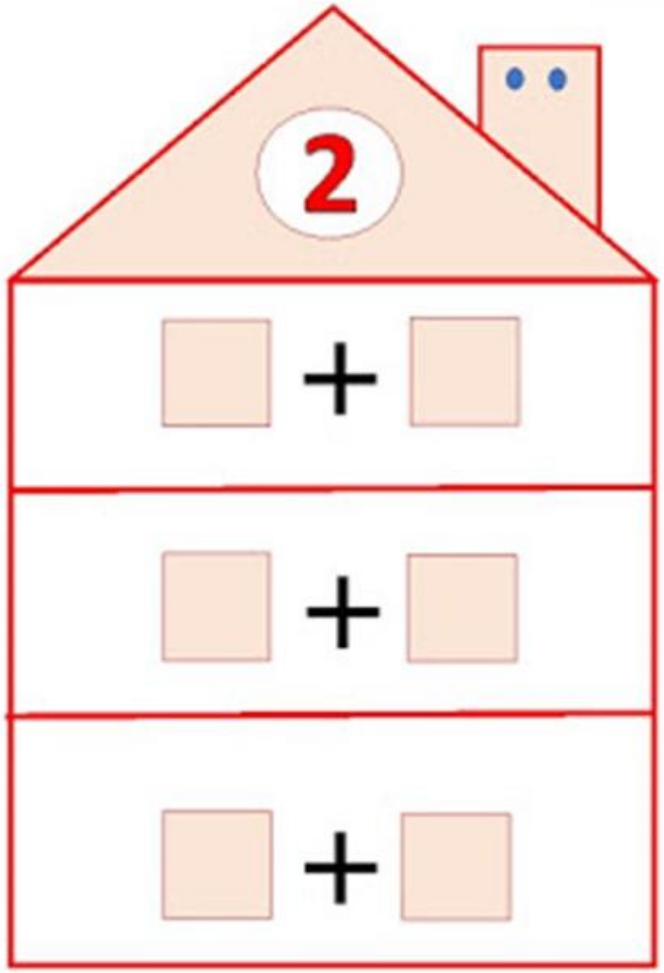

ANTERIOR

POSTERIOR

TODO SOBRE O NÚMERO 3

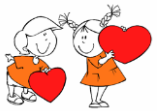

EN PUNTIÑOS

O SEU NOME É

PINTA OS CADRADOS

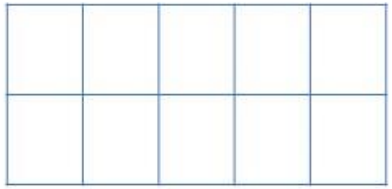

NAS MANS

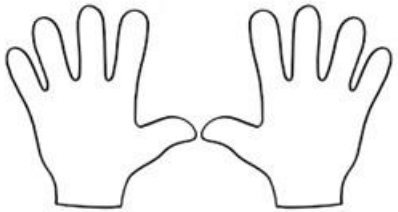

ANTERIOR

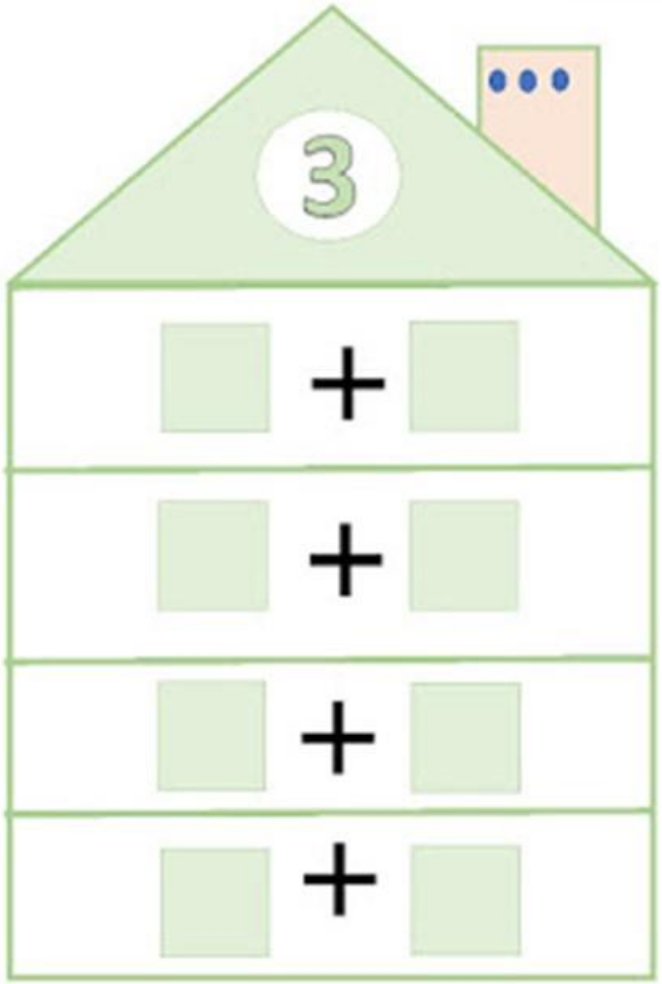

POSTERIOR

TODO SOBRE O NÚMERO 4

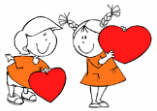

EN PUNTIÑOS

O SEU NOME É

PINTA OS CADRADOS

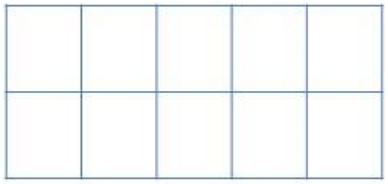

NAS MANS

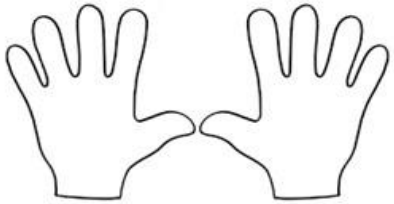

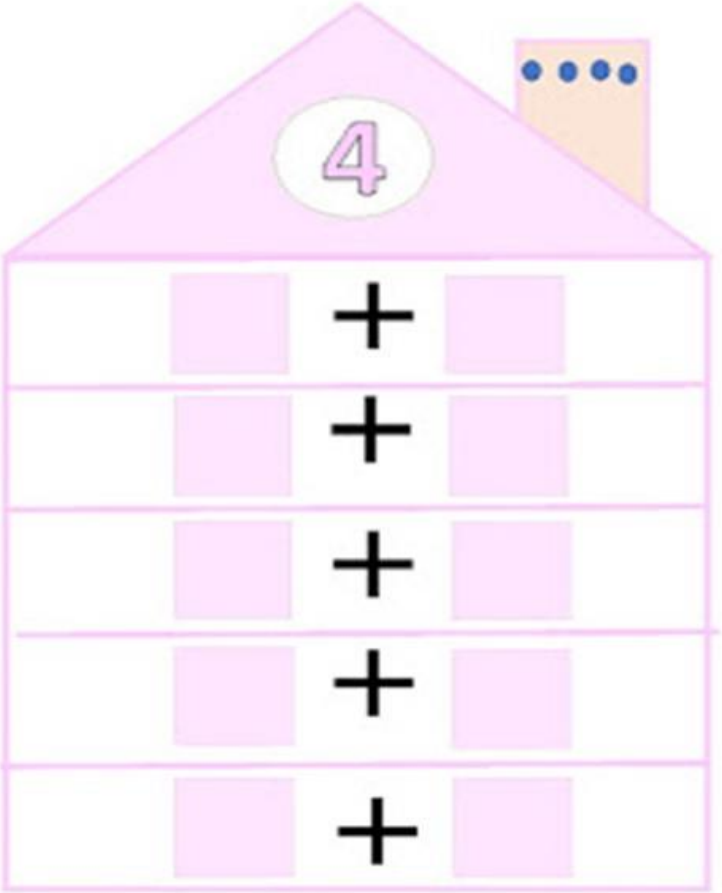

ANTERIOR

POSTERIOR

TODO SOBRE O NÚMERO 5

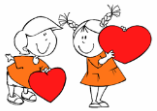

EN PUNTIÑOS

O SEU NOME É

PINTA OS CADRADOS

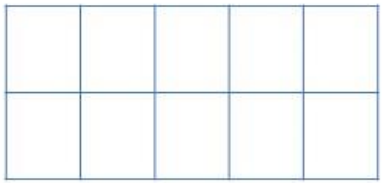

NAS MANS

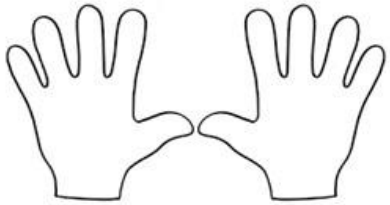

ANTERIOR

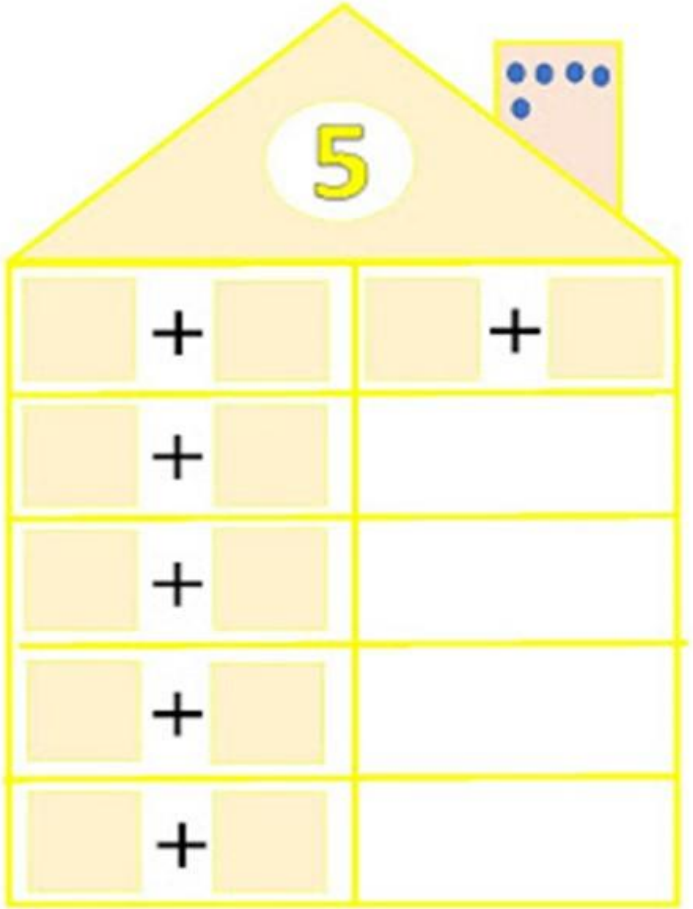

POSTERIOR

TODO SOBRE O NÚMERO 6

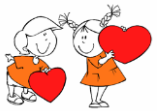

EN PUNTIÑOS

O SEU NOME É

PINTA OS CADRADOS

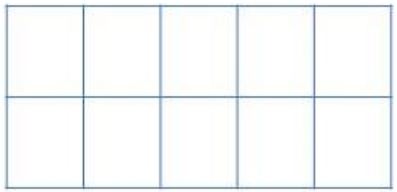

NAS MANS

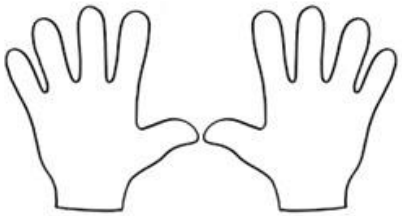

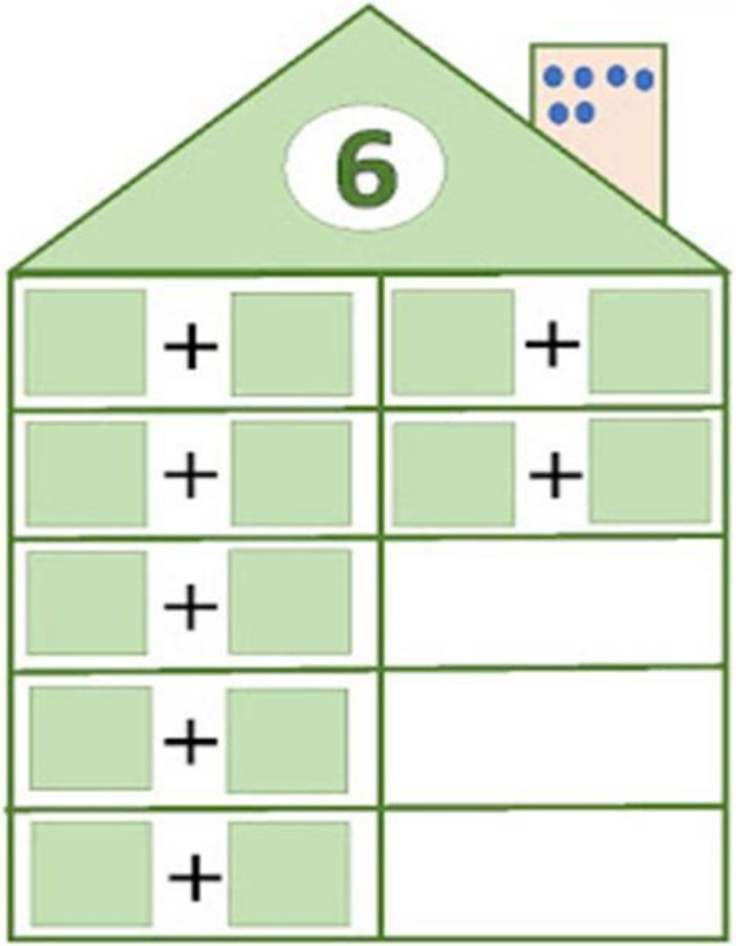

ANTERIOR

POSTERIOR

TODO SOBRE O NÚMERO 7

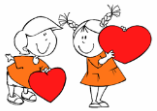

EN PUNTIÑOS

O SEU NOME É

PINTA OS CADRADOS

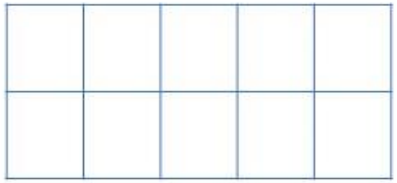

NAS MANS

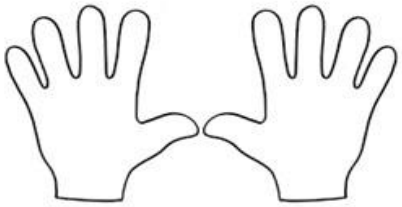

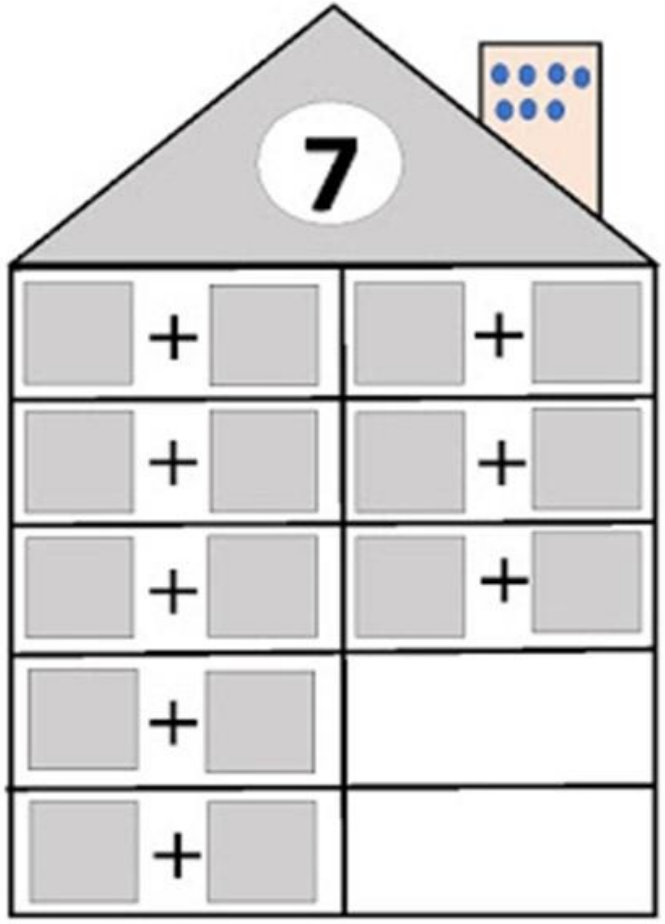

ANTERIOR

POSTERIOR

TODO SOBRE O NÚMERO 8

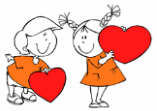

EN PUNTIÑOS

O SEU NOME É

PINTA OS CADRADOS

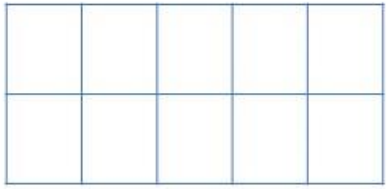

NAS MANS

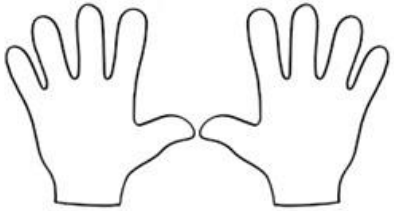

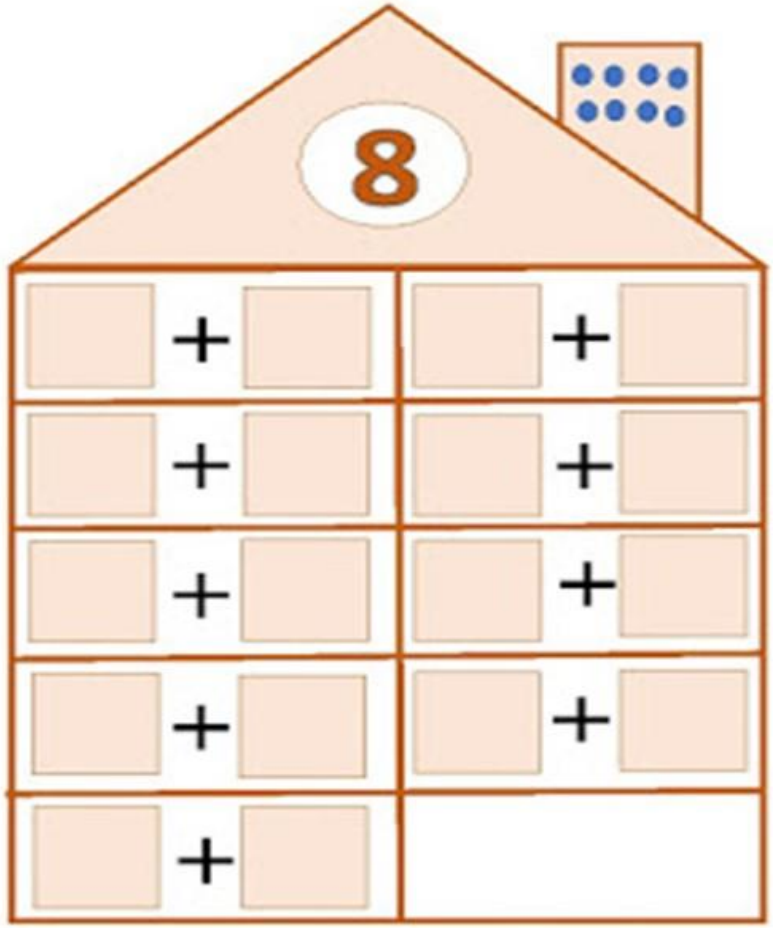

ANTERIOR

POSTERIOR

TODO SOBRE O NÚMERO 8

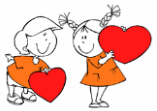

EN PUNTIÑOS

O SEU NOME É

PINTA OS CADRADOS

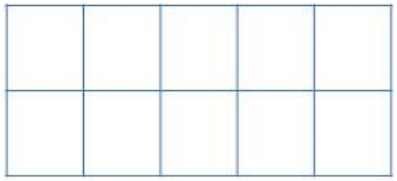

NAS MANS

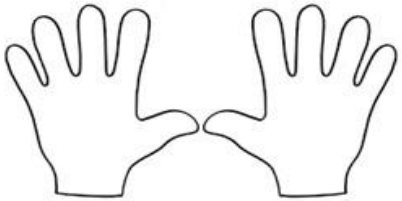

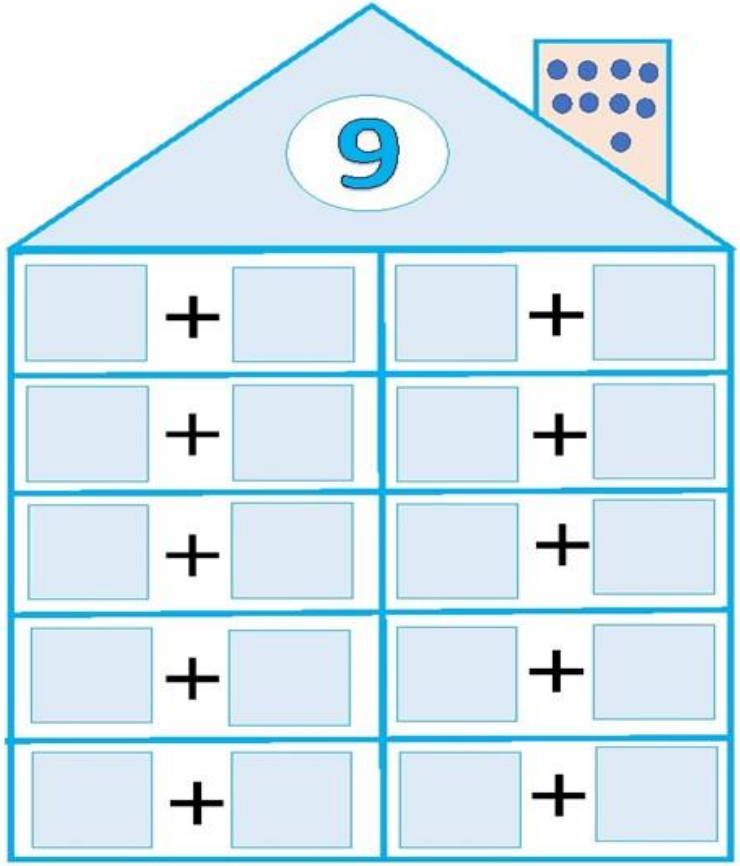

ANTERIOR

POSTERIOR

TODO SOBRE O NÚMERO 10

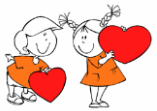

EN PUNTIÑOS

O SEU NOME É

PINTA OS CADRADOS

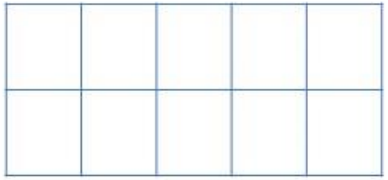

NAS MANS

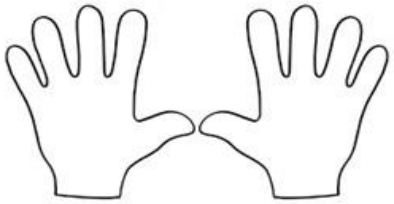

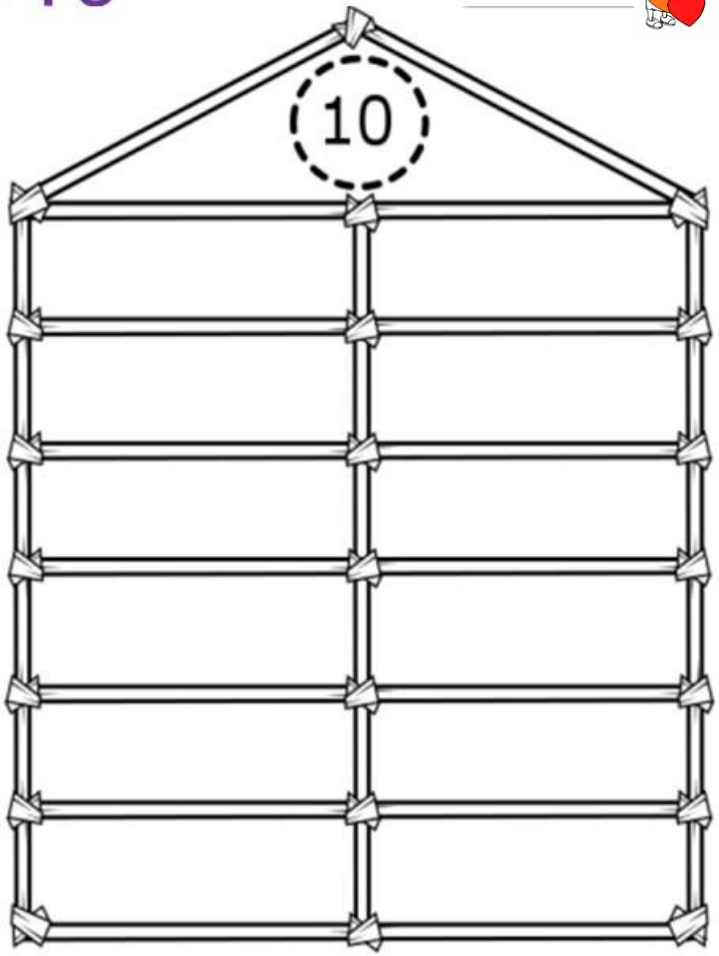

ANTERIOR

POSTERIOR

RECORTA E PEGA A FAMILIA DO 10

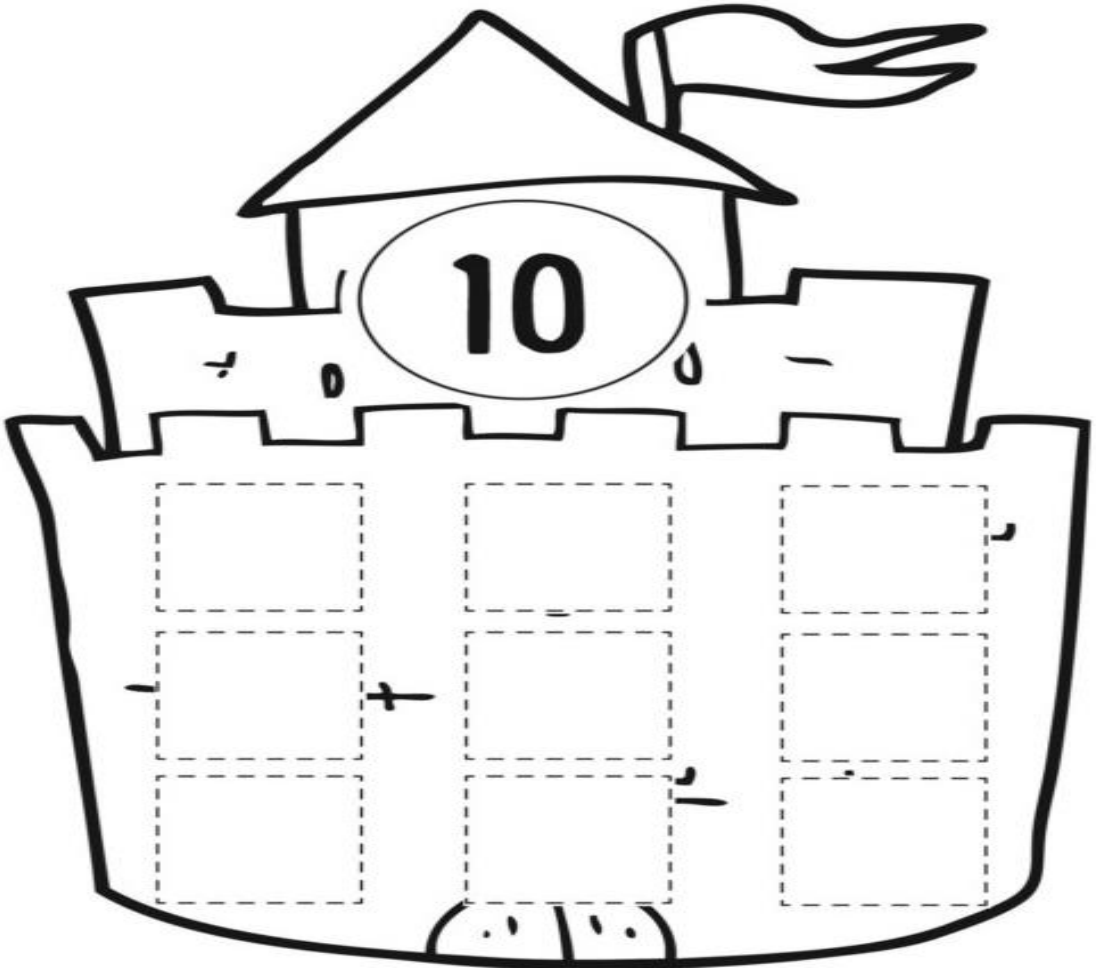

FICHAS RECORTABLES

11	12
13	14
15	16
17	18
19	

COMPLETA OS NÚMEROS QUE FALTAN

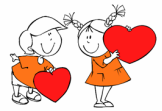

9		11
10		12
11		13
12		14
13		15
14		16
15		17
16		18

CONTA E COLOREA O NÚMERO

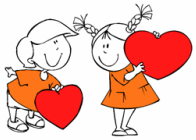

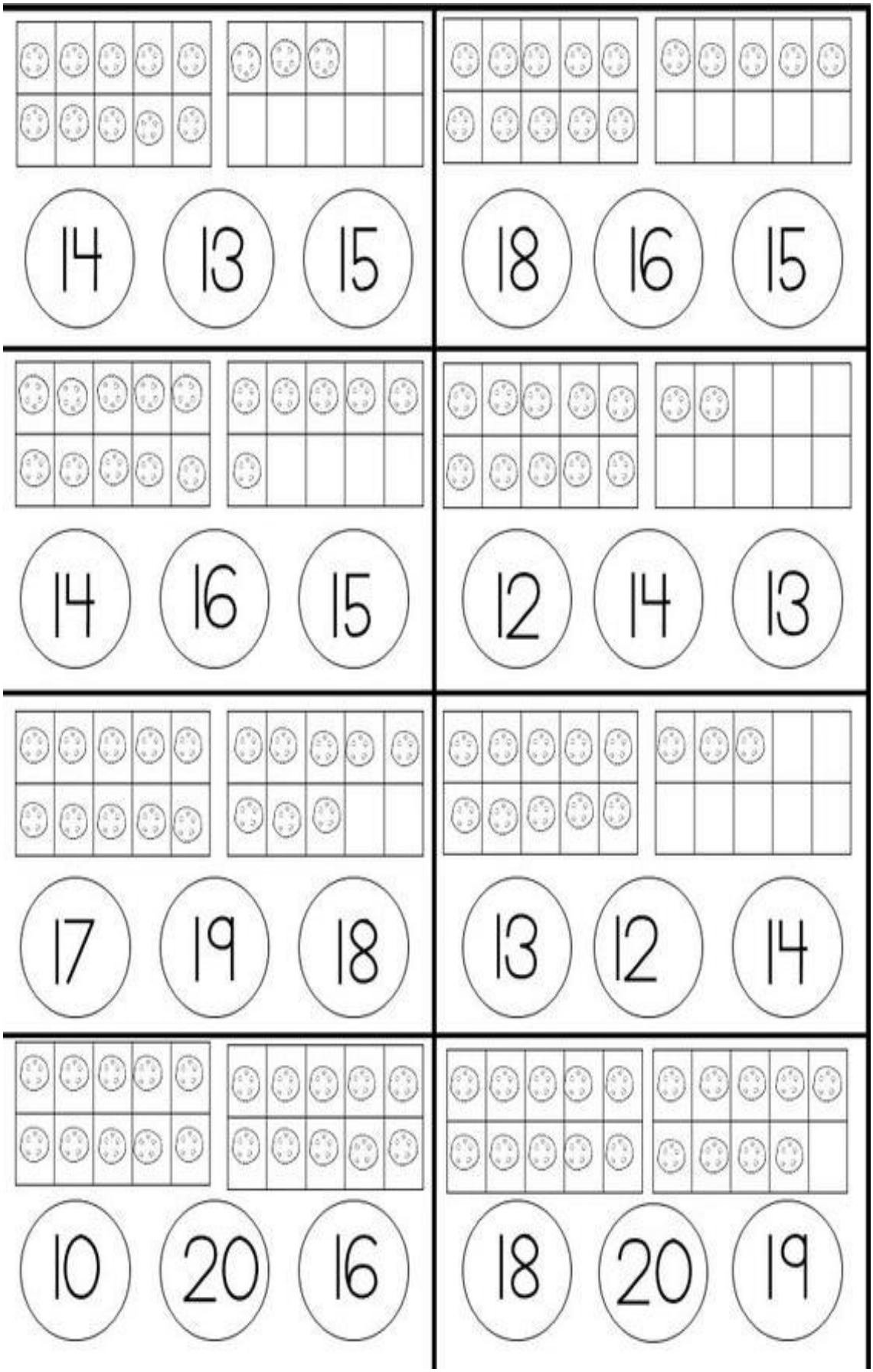

COLOREA OS CADRADOS QUE INDICA O NÚMERO

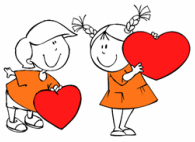

13	20	17
19	15	18
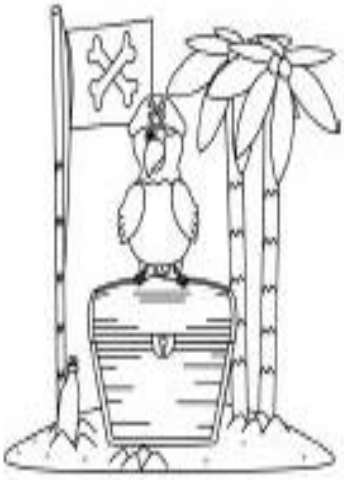	12	16

RECORTA E PEGA A FAMILIA DO 20

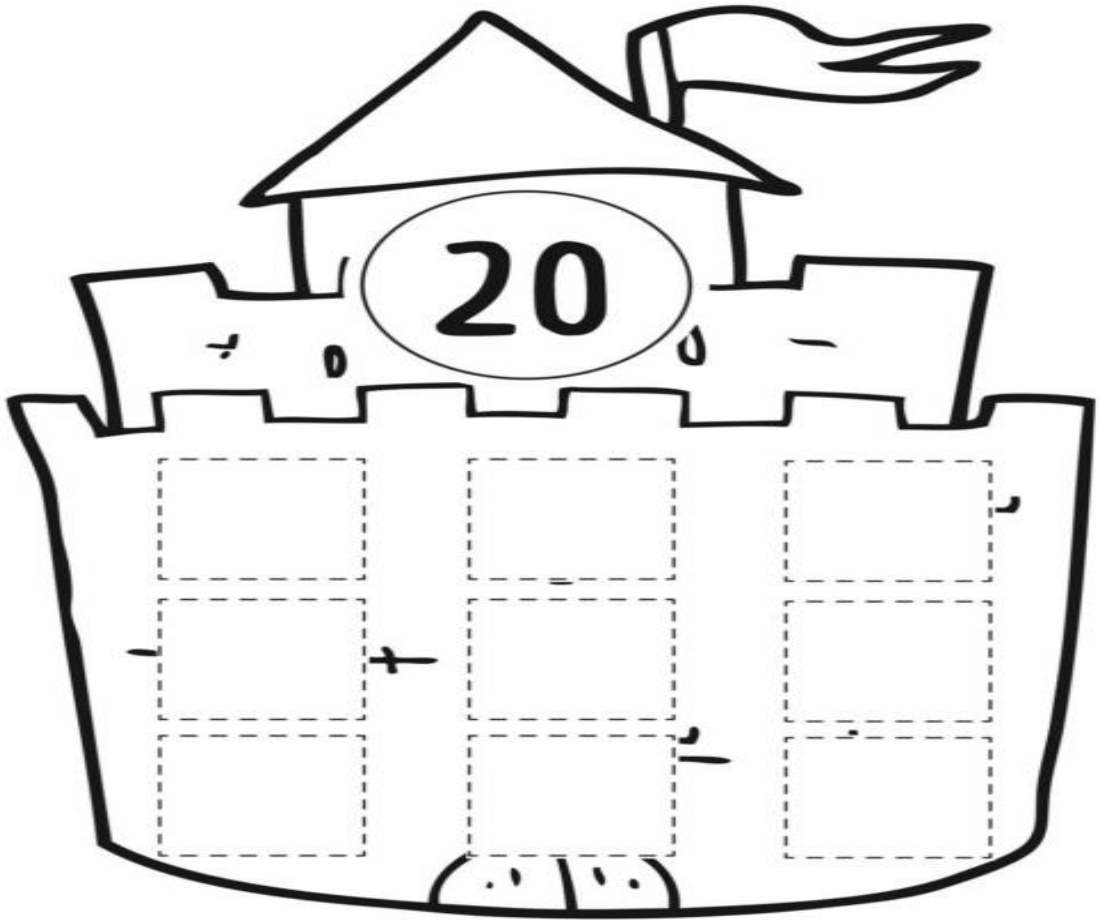

FICHAS RECORTABLES

21	22
23	24
25	26
27	28
29	

COMPLETA OS NÚMEROS QUE FALTAN

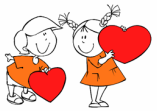

	22	
23		25
	28	

	20	
25		27
	29	

RECORTA E PEGA A FAMILIA DO 30

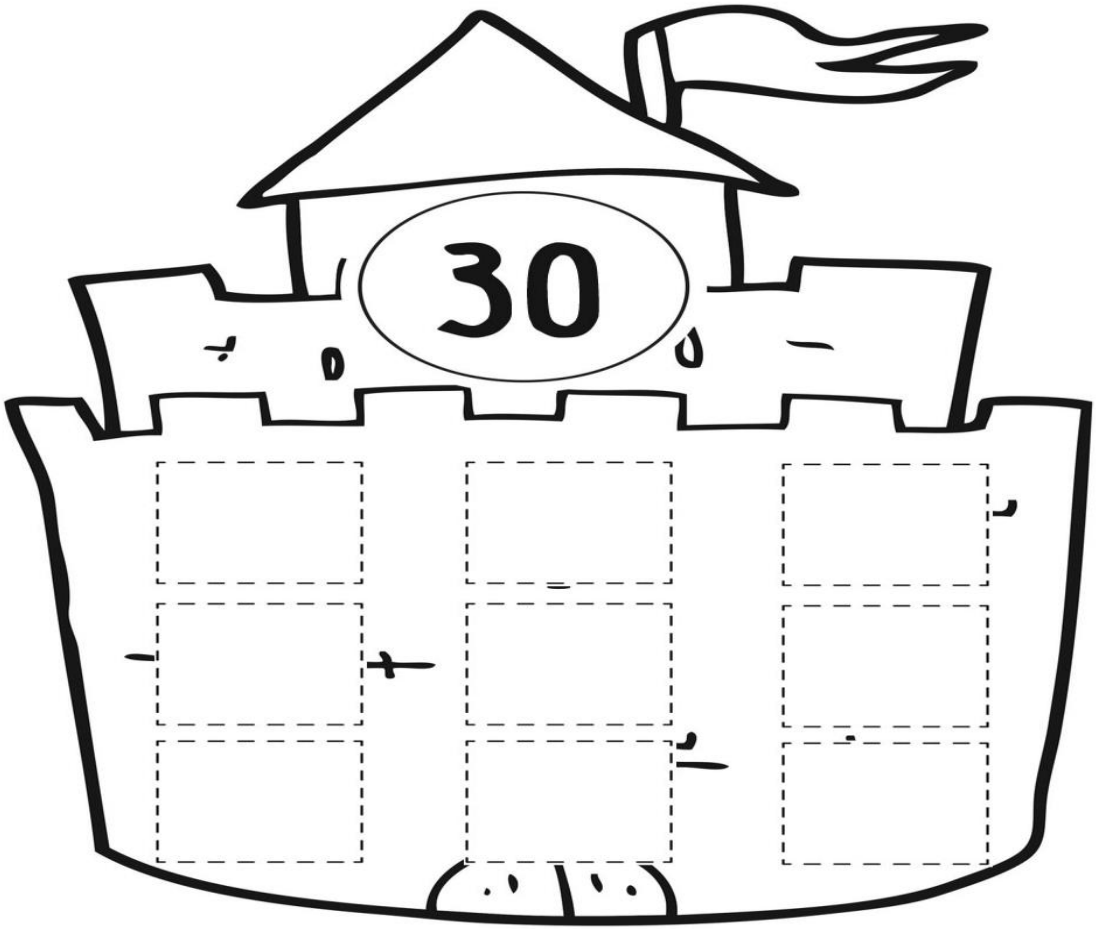

FICHAS RECORTABLES

31	32
33	34
35	36
37	38
39	

COMPLETA OS NÚMEROS QUE FALTAN

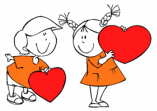

	33	
37		39
	35	

	31	
38		39
	30	

RECORTA E PEGA A FAMILIA DO 40

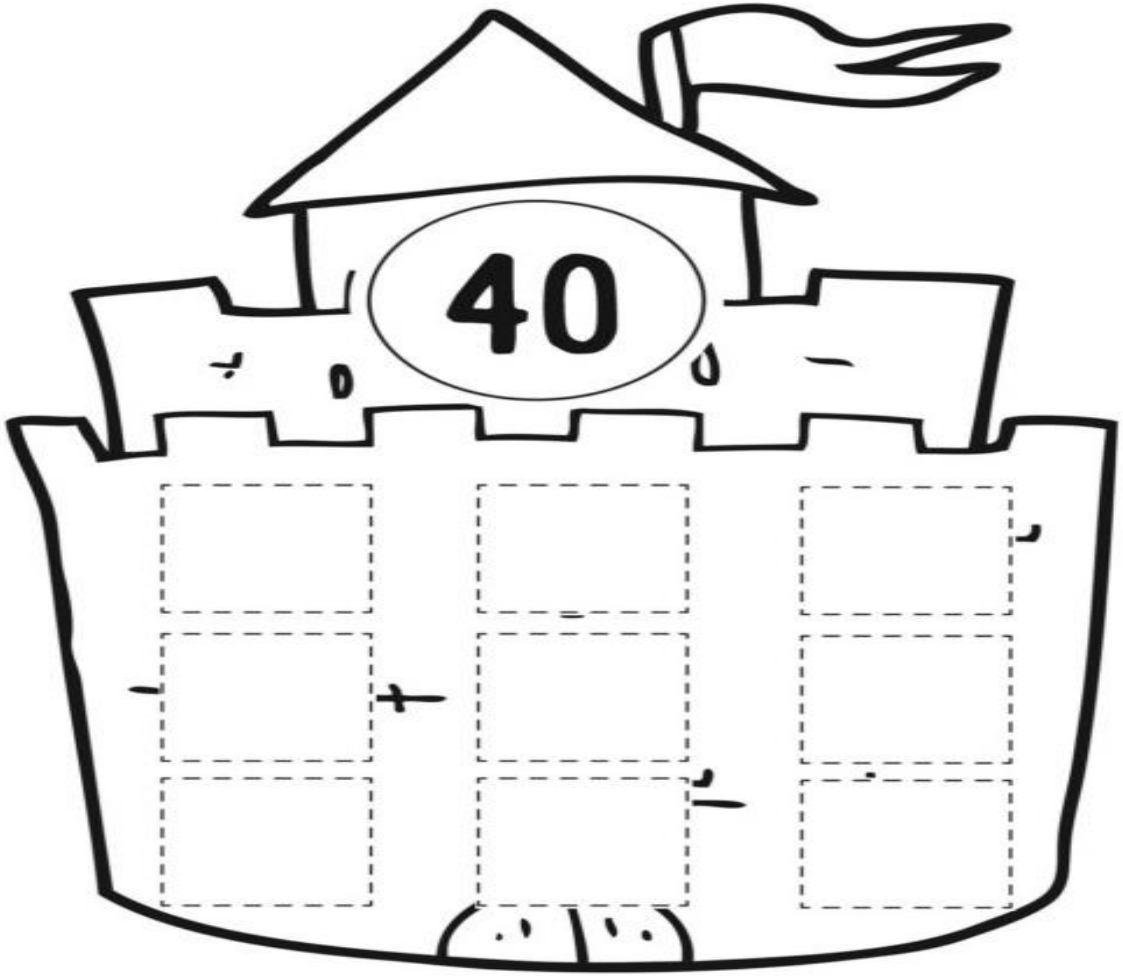

FICHAS RECORTABLES

41	42
43	44
45	46
47	48
49	

COMPLETA OS NÚMEROS QUE FALTAN

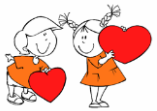

	42	

44		46

	47	

	49	

39		41

	41	

RECORTA E PEGA A FAMILIA DO 50

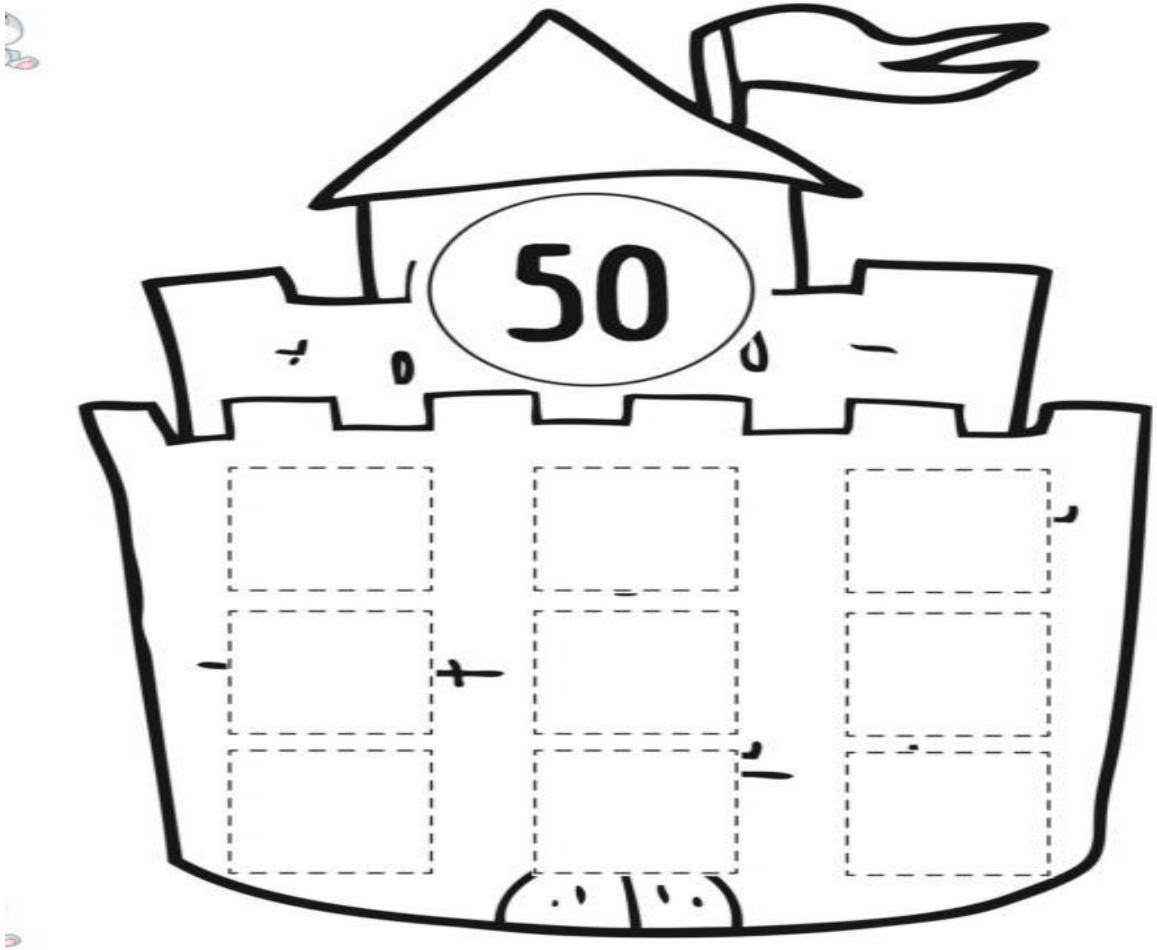

FICHAS RECORTABLES

51	52
53	54
55	56
57	58
59	

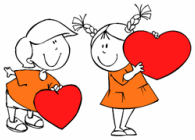

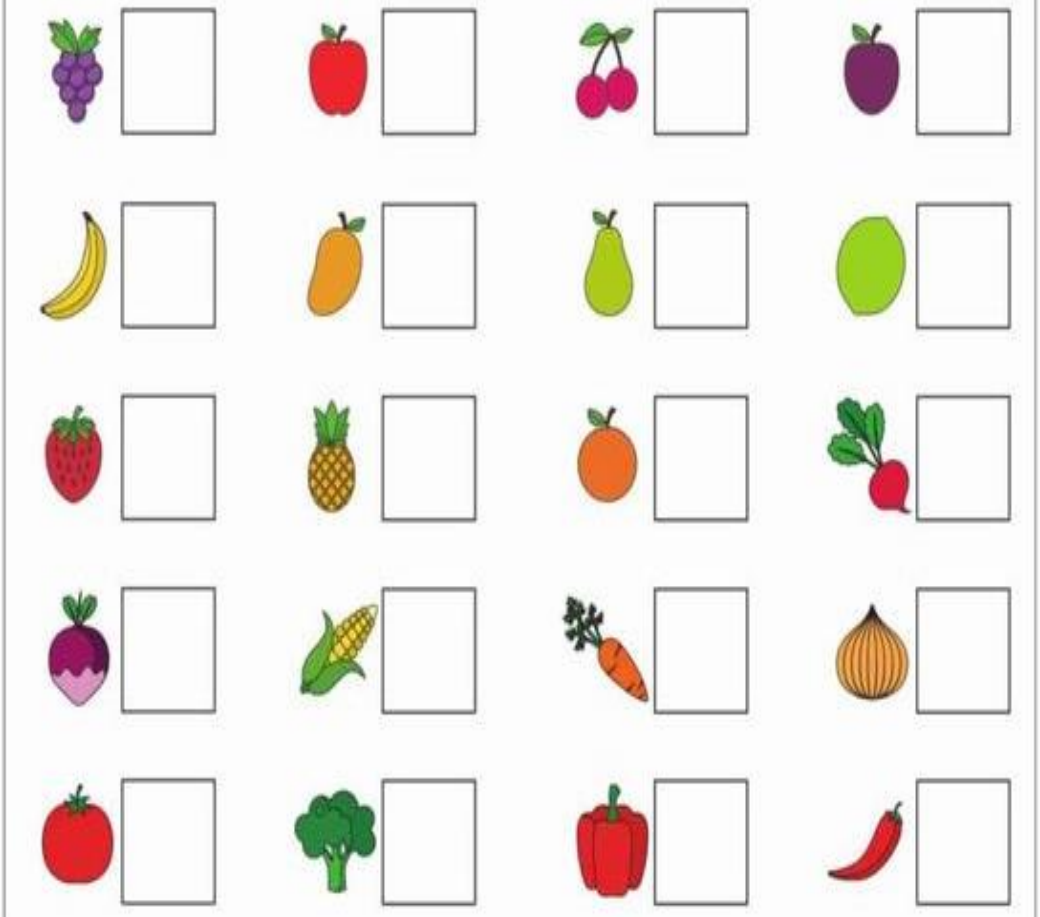

DESCOBRE OS NÚMEROS AGACHADOS NAS FROITAS E ESCRIBEO

1	2	3		5			8		
11			14		16	17		19	20
21		23		25	26		28		30
31	32		34	35		37		39	40
41	42	43			46			49	50