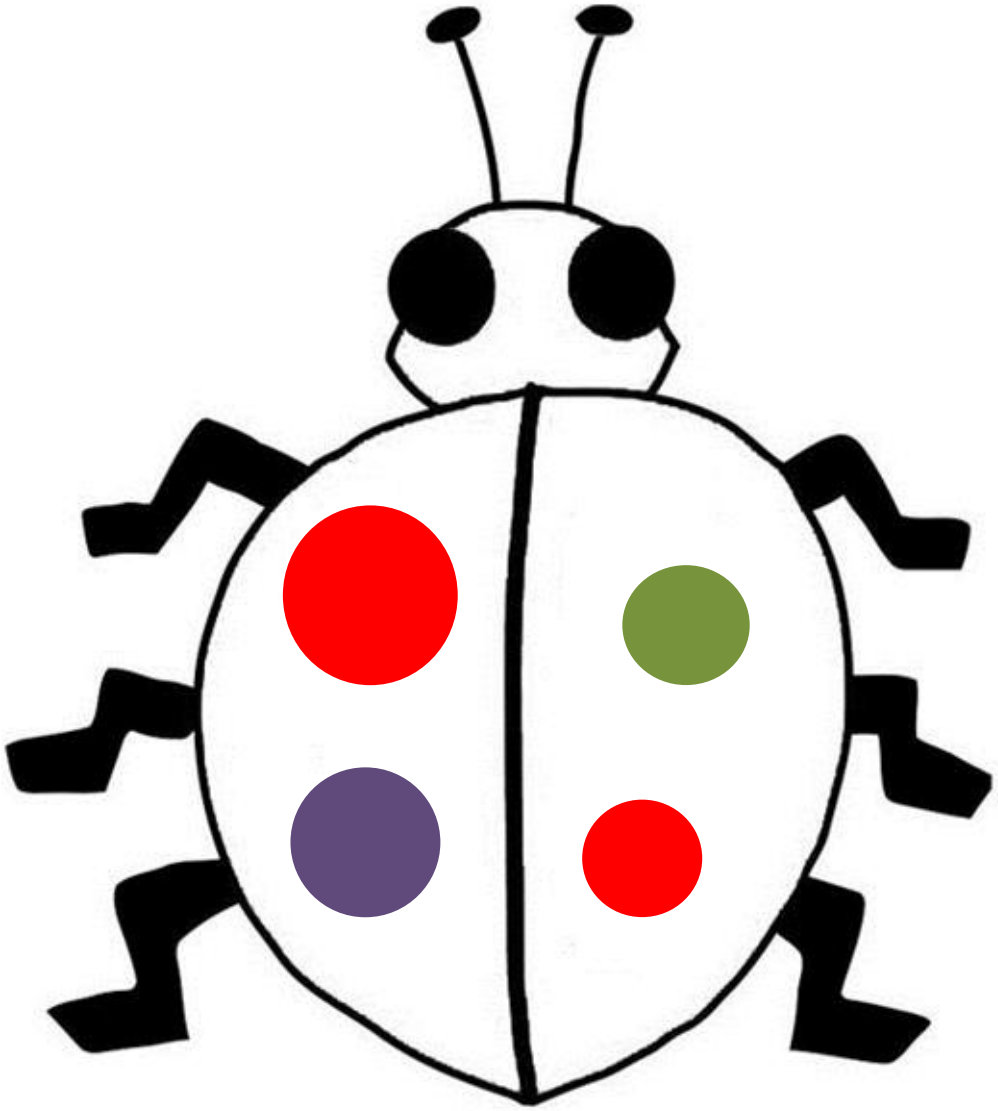

2 + 2 = 4

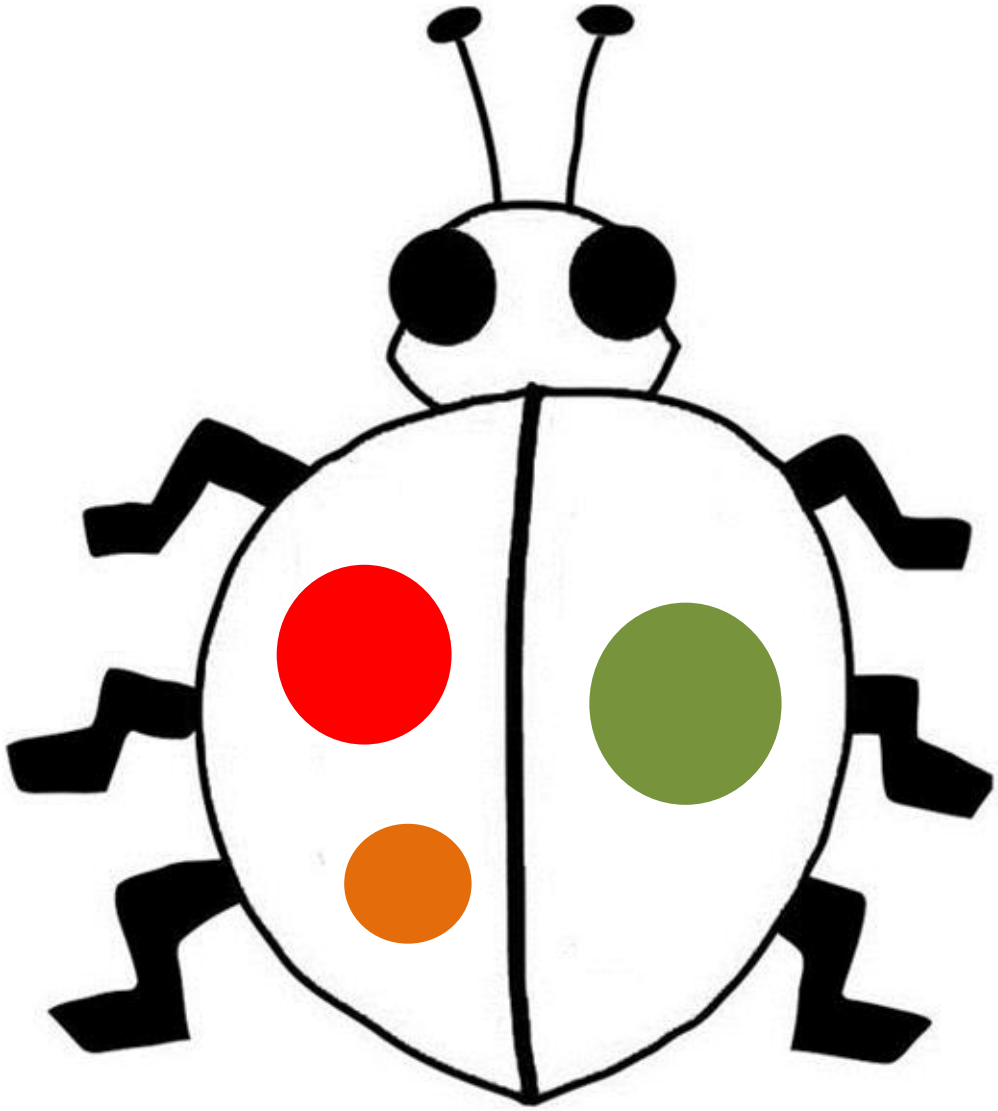

2 + 1 = ☐

CRA Ponte da Pedra

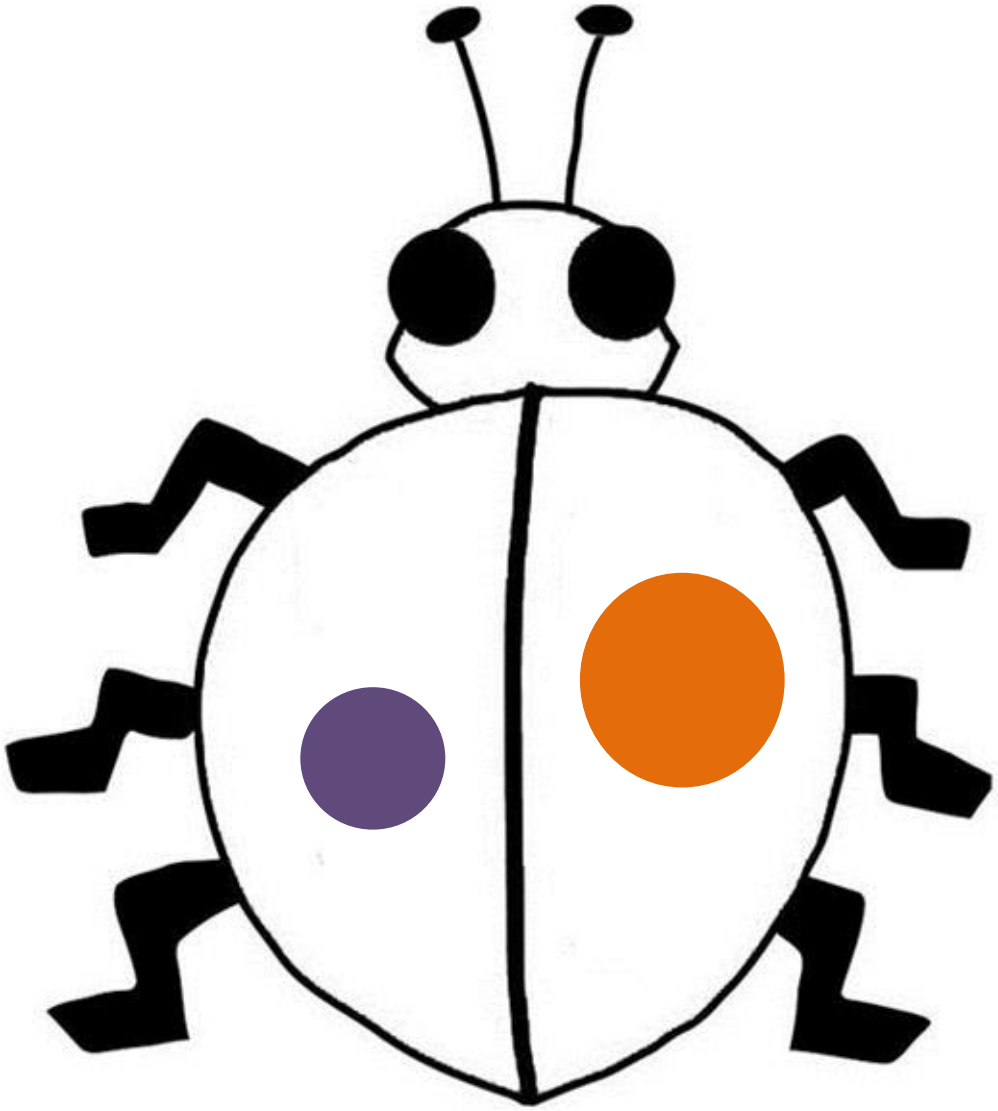

1 + 1 = ☐

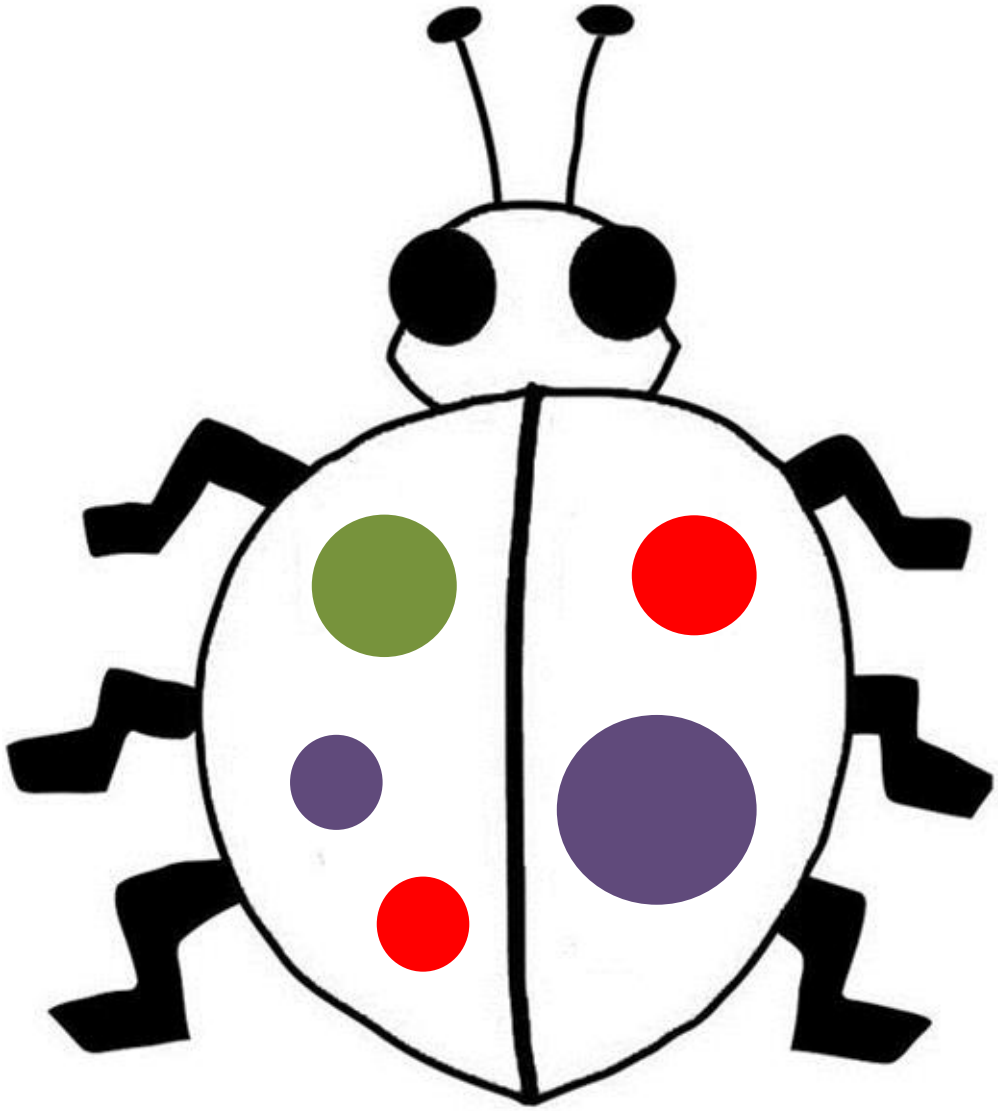

3 + 2 = ☐

CRA Ponta da Pedra

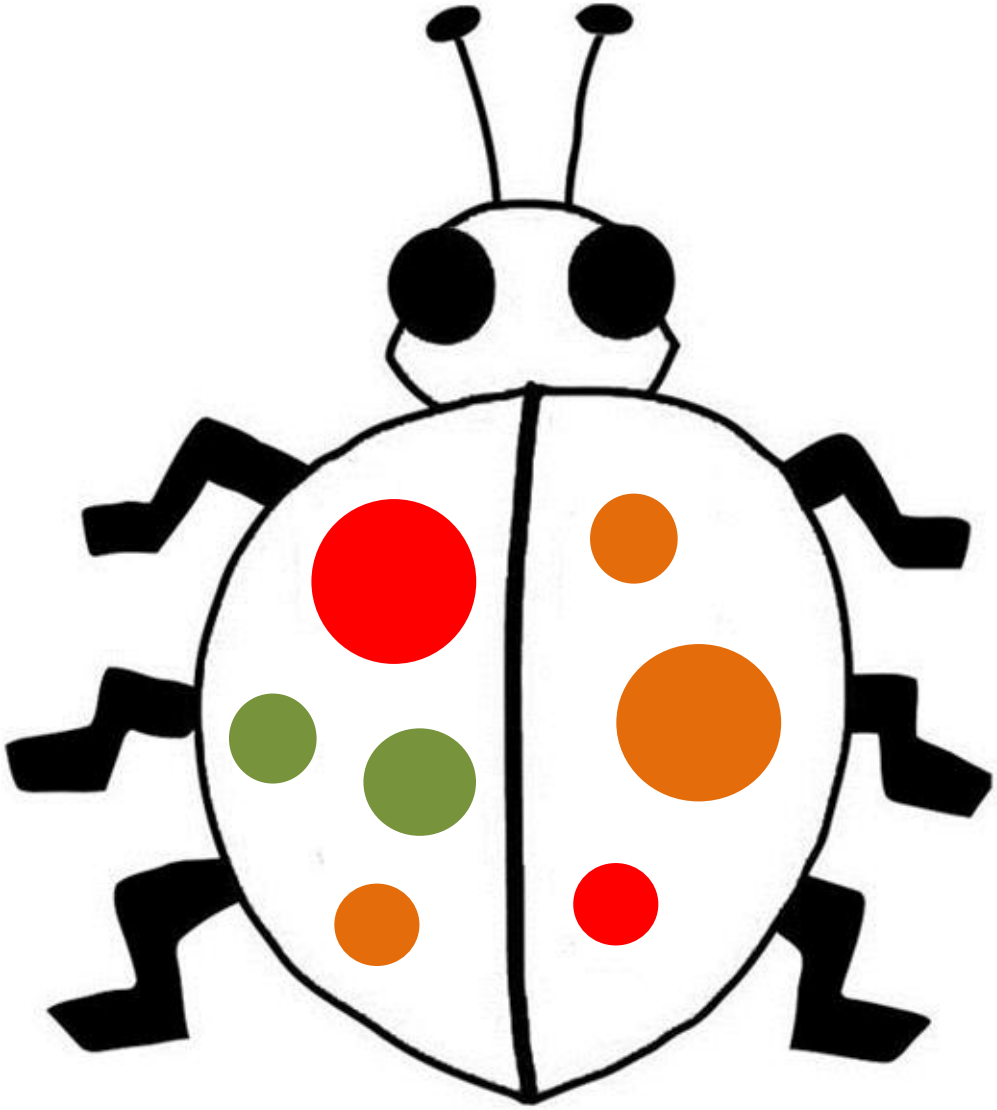

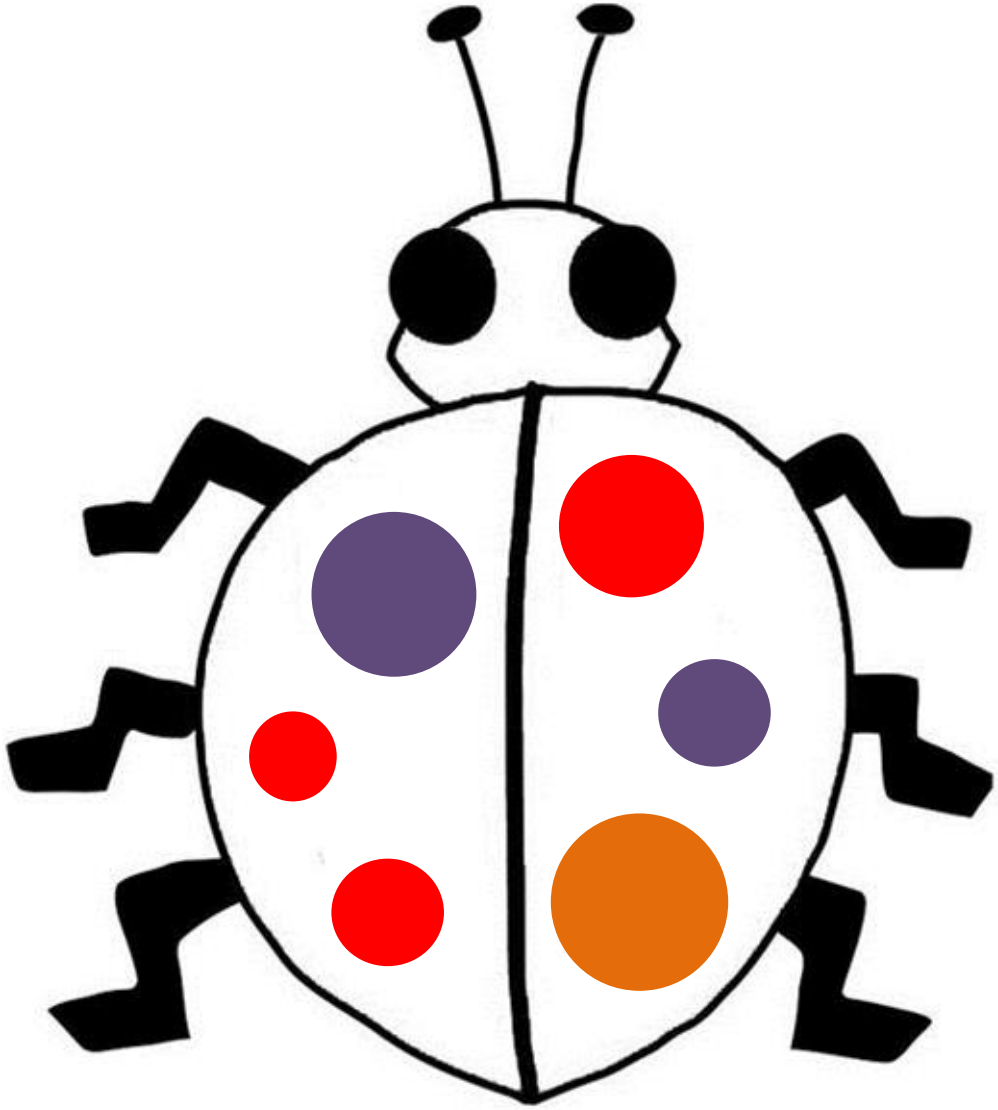

4 + 3 = ☐

3 + 3 = ☐

CRA Ponte da Pedra

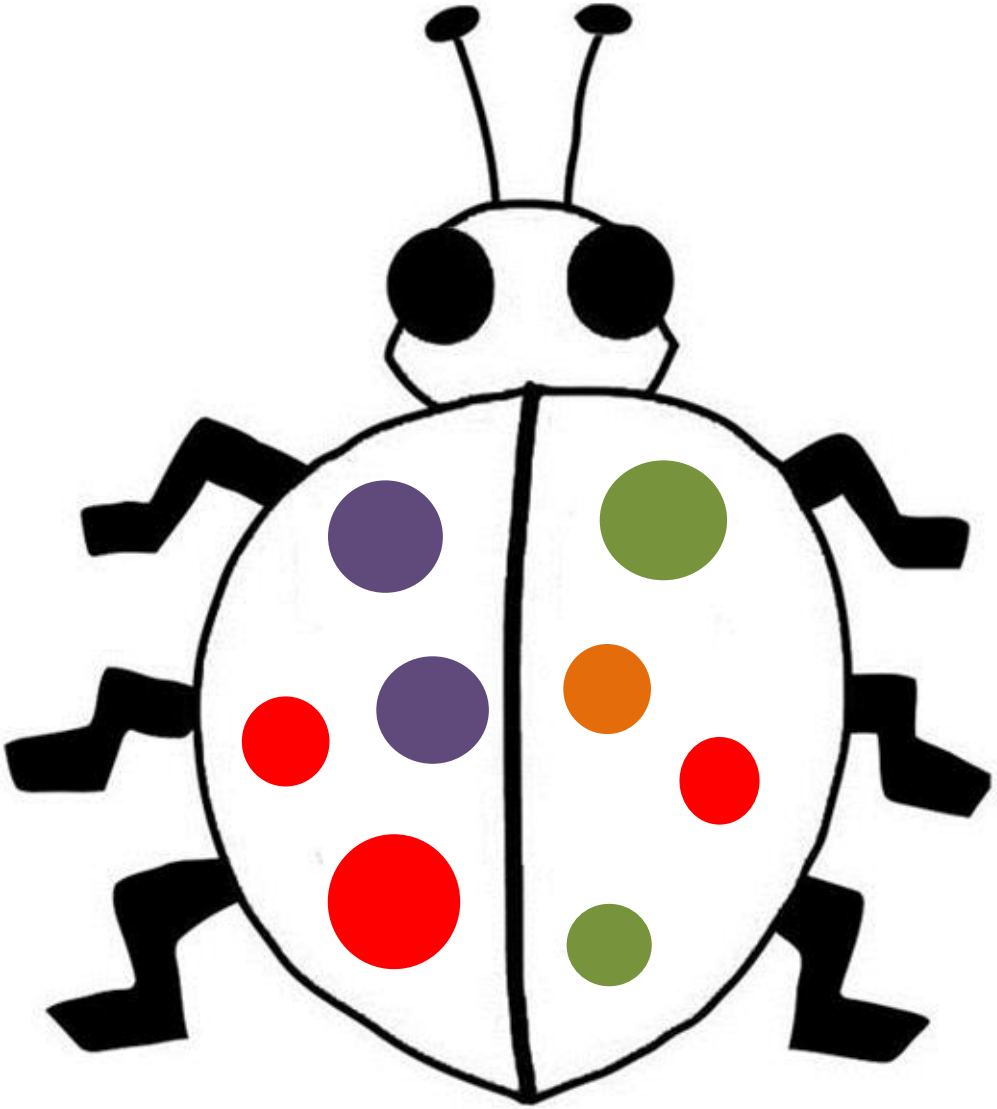

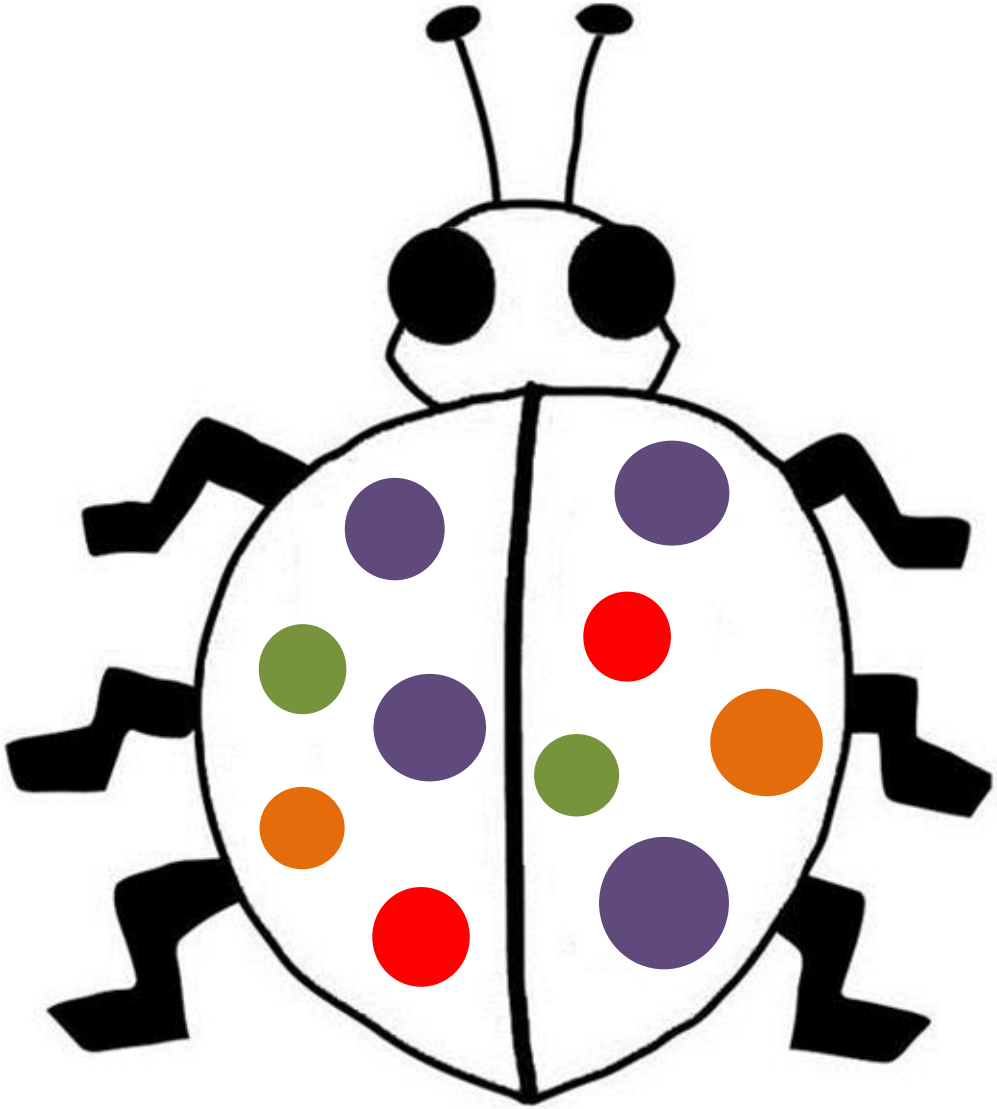

4 + 4 = ☐

5 + 5 = ☐

CRA Ponte da Pedra