21422

Los números del 50 al 59

FICHA 21

Nombre _____ Fecha _____

REFUERZO

1 Cuenta y completa.

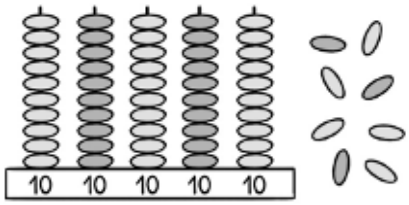

D	U
5	8

50 + 8 = 58

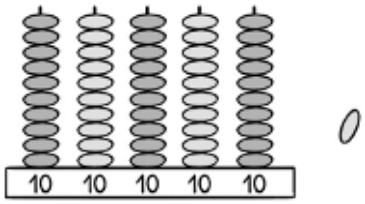

D	U

___ + ___ = ___

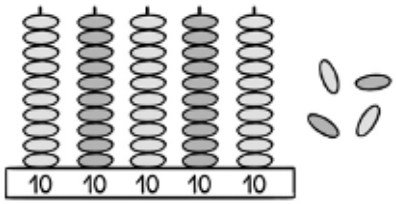

D	U

___ + ___ = ___

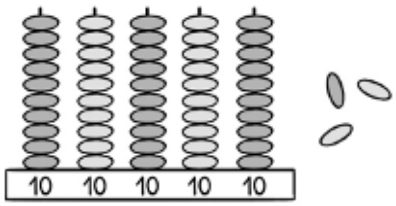

D	U

___ + ___ = ___

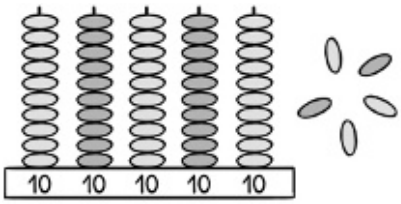

D	U

___ + ___ = ___

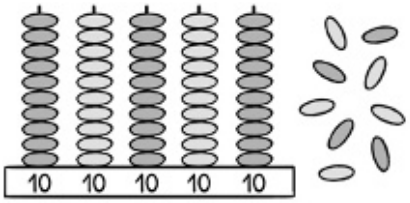

D	U

___ + ___ = ___

Material fotocopiable © 2011 Santillana Educación, S. L.