1 Remember the story. Read and write *true* or *false*.

1 Lily's going to the Witch and Wizard Convention. false
2 Wanda goes shopping. _____
3 Lily breaks a bowl. _____
4 Lily puts 30 bars of chocolate into the bowl. _____
5 Izzy's a wizard. _____
6 There's ketchup on the invitation. _____
7 Wanda finds lots of cake ingredients in the cupboard. _____
8 Wanda's angry when she sees the giant cake. _____

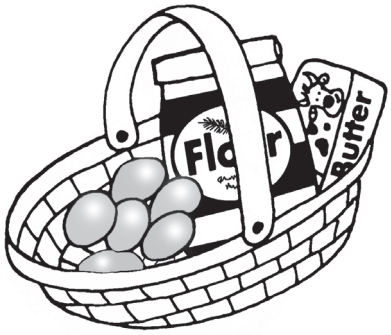

2 Look, read and write.

~~butter~~ ~~chocolate~~ flour 6 eggs onions milk

1 There's some butter.
2 There isn't any chocolate.
3 _____
4 _____
5 _____
6 _____

3 Draw the ingredients for a salad or a cake. Write.

Recipe for: _____

Ingredients

_____
_____
_____
_____
_____
_____
_____

1 Find twelve words. Write.

w	u	b	o	i	l	y	w	t	m	y
n	y	b	h	a	f	j	n	h	n	w
i	b	u	t	t	e	r	z	f	n	e
f	l	o	u	r	d	c	y	b	k	i
o	u	x	l	x	t	j	n	y	m	g
m	i	d	i	l	a	r	j	w	i	h
s	y	m	a	q	z	p	l	q	l	p
u	s	s	d	p	y	e	s	p	k	v
g	b	n	d	f	e	u	l	r	z	z
a	m	a	c	p	s	a	d	e	w	o
r	j	x	l	v	c	h	o	p	a	d

Cooking words	Food words
weigh	

2 Write. Use the words from activity 1.

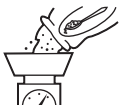

1 Weigh some _____.

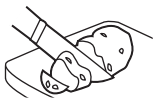

2 _____ a potato.

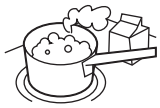

3 _____ some _____

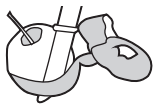

4 _____ an apple.

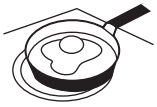

5 _____ an egg.

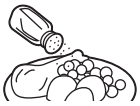

6 _____ some _____

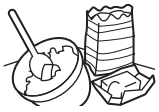

7 _____ some _____ and _____

3 Write. Draw and write.

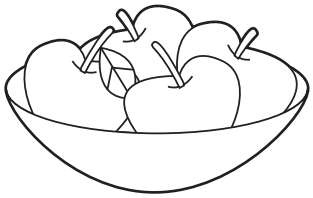

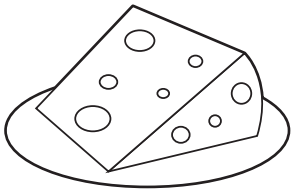

apples ✓ pears ✗ cheese ✓ butter ✗

bananas ✗ juice ✓ milk ✗ sandwiches ✓

1 There are some apples.
2 _____
3 _____
4 _____
5 _____
6 _____
7 _____
8 _____

1 Read. Write *A* or *B*.

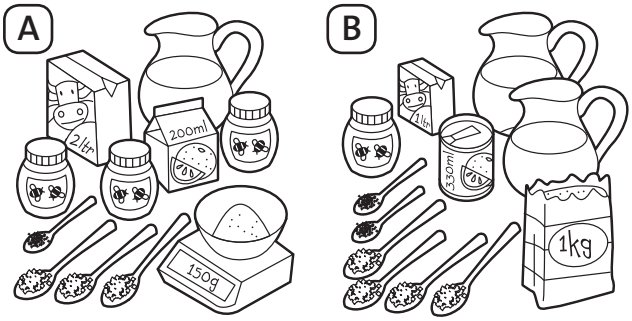

1 There's one litre of milk. B
2 There are 200 millilitres of juice. ____
3 There are two jugs of water. ____
4 There are four tablespoons of sugar. ____
5 There are three jars of honey. ____
6 There's one teaspoon of coffee. ____

2 Look and write. Use the pictures from activity 1.

1 (A) milk
There are two litres of milk.

2 (A) sugar
_____

3 (A) coffee
_____

4 (B) juice
_____

5 (B) flour
_____

6 (B) honey
_____

3 Write questions and answers.

Recipe for banana pancakes

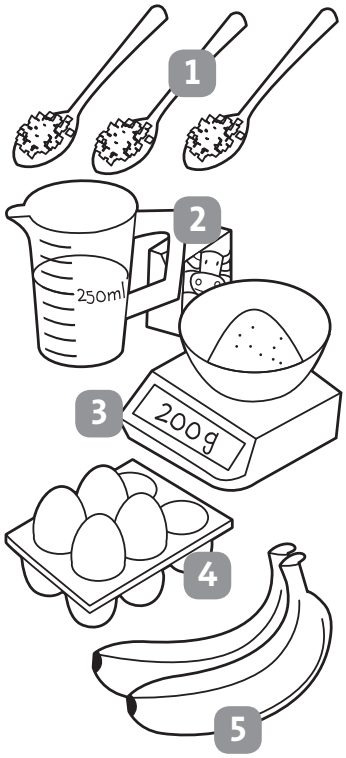

1 How much sugar is there?
There are three tablespoons of sugar.

2 _____
_____

3 _____
_____

4 _____
_____

5 _____
_____

Learn more!

Table 1

kilo-	hecto-	deca-	1 unit	deci-	centi-	milli-
k	h	da		d	c	m
1000	100	10	1	0.1	0.01	0.001

- Measurements (metres, litres and grams) are divided into big or small units.
- The biggest unit is *kilo-*; the smallest unit is *milli-*.

Table 2

kilo-	hecto-	deca-	1	deci-	centi-	milli-
			1 gram =	10 decigrams =	100 centigrams =	1000 milligrams
1 kilometre =	10 hectometres =	100 decametres =	1000 metres			

- We can use a table to convert measurements.
- Here's an example: 1 gram is the same as 1000 milligrams.
  1 kilometre is the same as 1000 metres.

1 Look at Table 2 and complete.

kilo-	hecto-	deca-	1	deci-	centi-	milli-
			5 litres	50 decilitres	_____ _____	_____ _____
2 kilometres	20 hectometres	_____ _____	_____ _____			
			_____ _____	_____ _____	_____ _____	4000 milligrams

2 Look at the table in activity 1 and complete the sentences.

1 There are _____ centilitres in 5 litres.

2 There are _____ metres in 2 kilometres.

3 There are 400 centigrams in _____ grams.