4 Observa y calcula cuántas fichas hay.

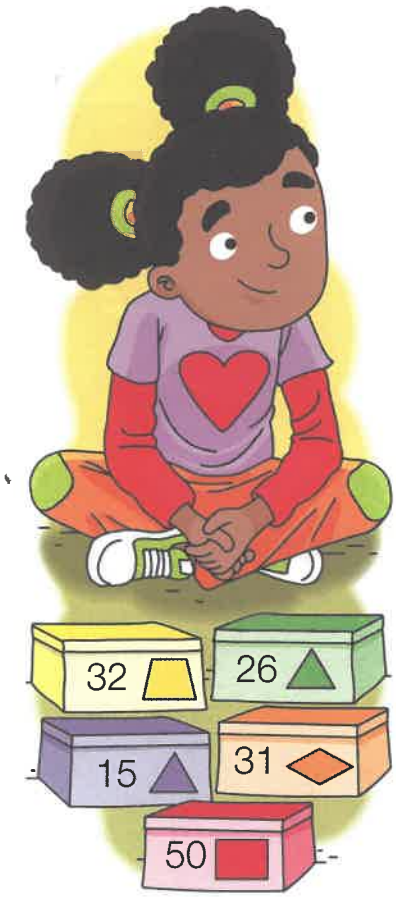

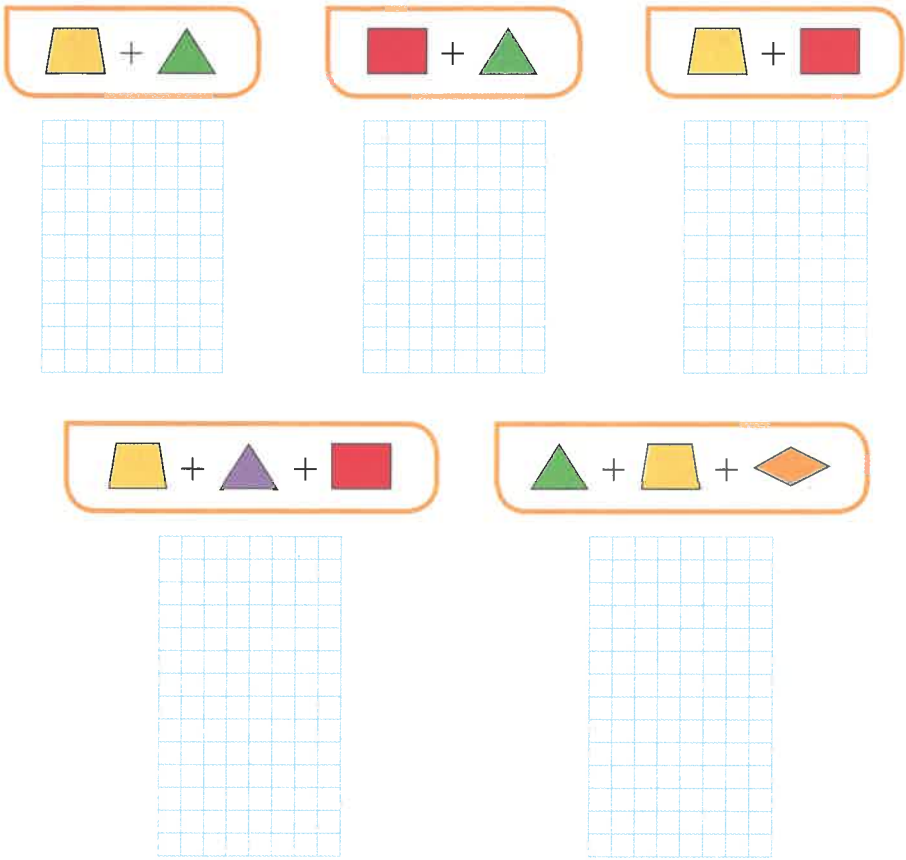

5 Resuelve.

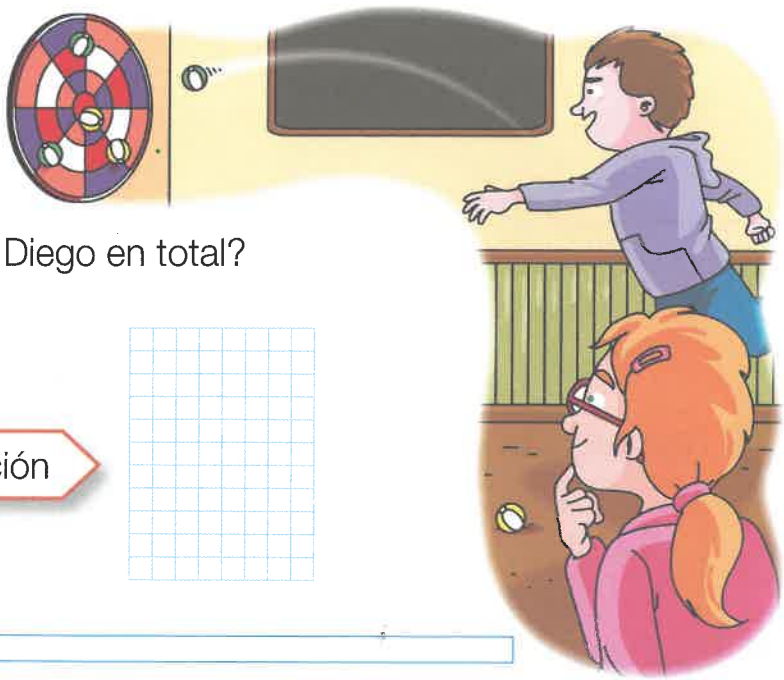

Laura ▶ 65 puntos

Diego ▶ 32 puntos

¿Cuántos puntos tienen Laura y Diego en total?

Datos ▶ ☐ y ☐

Operación ▶

Solución ▶